4ono.com
Perfect solution to all problems

Tips, Tricks, General Knowledge, Current Affairs, Latest Sample, Previous Year, Practice Papers with solutions.

CBSE 12th Physics 2015 Unsolved Paper Delhi Board

Buy Solution: *http://www.4ono.com/cbse-12th-physics-solved-previous-year-papers/*

Note

This pdf file is downloaded from www.4ono.com. Editing the content or publicizing this on any blog or website without the written permission of Rewire Media is punishable, the suffering will be decided under DMCA

4ono.com 4ono.com 4ono.com 4ono.com 4ono.com 4ono.com 4ono.com 4ono.com 4ono.com 4ono.com 4ono.com 4ono.com 4ono.com

CBSE 12th Physics 2015 Unsolved Paper Delhi Board

TIME - 3HR. | QUESTIONS - 26

THE MARKS ARE MENTIONED ON EACH QUESTION

SECTION-A

Q.1. Define Capacitive reactance, Write its S.I. Units. *1 mark*

Q.2. What is the electric flux through a cube of side 1 cm which encloses an electric dipole? *1 marks*

Q.3. A concave lens of refractive index 1.5 is immersed in a medium of refractive index 1.65. What is the nature of the lens? *1 mark*

Q.4. How are side bands produced? *1 mark*

Q.5.

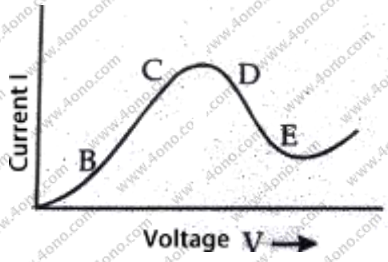

Graph showing the variation of current versus voltage for a material GaAs is shown in the figure. Identify the region of. *1 mark*

(i) Negative resistance

(ii) Where Ohm's law is obeyed.

SECTION-B

Q.6. A Proton and α – particle have the same De-Broglie wavelength. Determine the ratio of (i) their accelerating potentials (ii) their speeds. *2 marks*

Q.7. Show that the radius of the orbit in hydrogen atom varies as n^2, where n is the principal quantum number of the atom. *1 mark*

Q.8. Distinguish Between 'intrinsic' and 'extrinsic' semiconductors. *2 marks*

Download More @ www.4ono.com

4ono.com 4ono.com 4ono.com 4ono.com 4ono.com 4ono.com 4ono.com 4ono.com 4ono.com 4ono.com 4ono.com 4ono.com 4ono.com

Q.9. Use the mirror equation to show that an object placed between f and $2f$ of a concave mirror produces a real image beyond $2f$. *2 marks*

OR

Find an expression for intensity of transmitted light when a polaroid sheet is rotated between two crossed polaroids''. In which position of the sheet will the transmitted intensity be maximum?

Q.10. Use Kirchhoff's rules to obtain conditions for the balance condition in a Wheatstone bridge. *2 marks*

SECTION-C

Q. 11. Name the parts of the electro-magnetic spectrum which is

(a) suitable for radar systems used in aircraft navigation.

(b) used to treat muscular strain.

(c) used as a diagnostic tool in medicine.

Write in brief, how these waves can be produced. *3marks*

Q. 12. (i) A giant refracting telescope has an objective lens of focal length 15 m. If an eye piece of focal length 1.0 cm is used, what is the angular magnification of the telescope?

(ii) If this telescope is used to view the moon, what is the diameter of the image of the moon formed by the objective lens? The diameter of the moon is 3.48 x 10^6 m and the radius of lunar orbit is 3.8 x 10^8 m. *3 marks*

Q. 13. Write Einstein's photoelectric equation and mention which important features in photoelectric effect can be explained with the help of this equation. The maximum kinetic energy of the photoelectrons gets doubled when the wavelength of light incident on the surface changes from λ_1 to λ_2. Derive the expressions for the threshold wavelength and work function for the metal surface. *3marks*

Q. 14. In the study of Geiger-Marsdon experiment on scattering of α particles by a thin foil of golf, draw the trajectory of α- particles in the coulomb field of target nucleus. Explain briefly now one gets the information on the size of the nucleus from this study. *2 mark*

From the relation $R = R_0 A^{1/3}$, where R_0 is constant and a is the mass number of the nucleus, show that nuclear matter density is independent of A.

Download More @ www.4ono.com

4ono.com 4ono.com 4ono.com 4ono.com 4ono.com 4ono.com 4ono.com 4ono.com 4ono.com 4ono.com 4ono.com 4ono.com 4ono.com

OR

Distinguish Between nuclear fission and fusion. Show how in both these processes energy is released.

Calculate the energy release in MeV in the deuterium-tritium fusion reaction.

$$^{2}_{1}H + {}^{2}_{1}H \longrightarrow {}^{4}_{2}He + n$$

using the data:

$$m(^{2}_{1}H)=2.014102\ u$$

$$m(^{3}_{1}H)=3.016049\ u$$

$$m(^{4}_{2}He)=4.002603\ u$$

$$m_n = 1.008665\ u$$

$$1u = 931.5\ MeV/c^2$$

Q.15. Draw a block diagram of a detector for AM signal and show, using necessary processes and the waveform; how the original message signal is detected from the input AM wave. *3marks.*

Q.16. A cell of emf 'E' and internal resistance 'r' is connected across a variable load resistor R. Draw the plots of the terminal voltage V versus (i) R and (ii) the current I. It is found that when R = 4Ω, the current is 1 A and when R is increased to 9Ω, the current reduces to 0.5 A. Find the values of the emf E and internal resistance r. *3marks*

Q.17. Two capacitors of unknown capacitance C_1 and C_2 are connected first in series and then in parallel across a battery of 100 V. If the energy stores in the two combinations is 0.045 J and 0.25 respectively, determine the value of C_1 *and* C_2. Also calculate the charge on each capacitor in parallel combination. *3 marks*

Q.18. State the principle of working of a galvanometer. *3 marks*

A galvanometer of resistance G is converted into a voltmeter to measure up to V volts by connecting a resistance R_1 in series with the oil. If a resistance R_2 is connected in series with it, then it can measure up to V/2 volts, Find the resistance, in terms of R_1 and R_2, required to be connected convert it into a voltmeter that can read unto 2 V. Also find the resistance G of the galvanometer in terms of R_1 *and* R_2.

Download More @ www.4ono.com

4ono.com 4ono.com 4ono.com 4ono.com 4ono.com 4ono.com 4ono.com 4ono.com 4ono.com 4ono.com 4ono.com 4ono.com 4ono.com

Q.19. With what considerations in view, a photodiode is fabricated? State its working with the help of a suitable diagram.
Even through the current in the forward bias in known to be more than in the reverse bias, yet the photodiode works in reverse bias. What is the reason? *3 marks*

Q.20. Draw a circuit diagram of a transistor amplifier in CE configuration.
Define the terms: (i) input resistance and (ii)
Current amplification factor. How are these determined using typical input and output characteristics? *3 marks*

Q.21. Answer the following questions:
(a) In a double slit experiment using light of wavelength 600nm, the angular width of the fringe formed on a distant screen is 0.1^o. Find the spacing between the two slits.
(b) Lights of wavelength 5000 Å propagating in air gets partly reflected from the surface of water. How will the wavelengths and frequencies of the reflected and refracted light be affected? *3 marks*

Q.22. An inductor L of inductance $X_L$is connected in series with bulb B and an ac source. How would brightness of the bulb change when (i) number of turn in the inductor us reduced, (ii) and iron rod is inserted in the inductor and (iii) a capacitor of reactance $X_C = X_L$ is inserted in series in the circuit. Justify your answer in each case. *3marks*

SECTION-D

Q.23. A group of students while coming from the school noticed a box marked "Danger H.T. 2200 V" at a substation in the main street. They did not understand the utility of a such a high voltage, while they argued the supply was only 220 V. They asked their teacher this questions the next day. The teacher thought it to be an important question and therefore explained to the whole class. *4marks*

Answer the following questions:
(i) What device is used to bring the high voltage down to low voltage o a.c. current and what is the principle of its working?
(ii) Is it possible to use this device for bringing down the high d.c. voltage to the low voltage? Explain.
(iii) Write the values displayed by the students and the teacher.

Download More @ www.4ono.com

4ono.com 4ono.com 4ono.com 4ono.com 4ono.com 4ono.com 4ono.com 4ono.com 4ono.com 4ono.com 4ono.com 4ono.com 4ono.com

SECTION-E

Q.24. (a) State Ampere's circuital law. Use this law to obtain the expression for the magnetic field inside an air cored toroid of average radius 'r', having 'n' turns per unit length and carrying a steady current I.

(b)

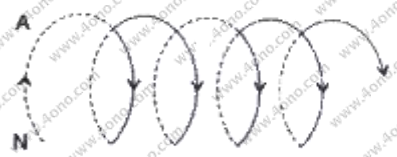

An observer to the left of a solenoid of N turns each of cross section area 'A' observers that a steady current I in it flows in the clockwise direction. Depict the magnetic field line due to the solenoid specifying its polarity and show that it acts as a bar magnet of magnetic moment m = NIA. *5marks*

OR

(a) Define mutual inductance and write its S.I. units.

(b) Derive an expression for the mutual inductance of two ling co-axial solenoids of same length wound one over the other.

(c) In an experiment, two coils C_1 *and* C_2 are placed close to each other. Find out the expression for the emf induced in the could C_1 due to a change in the current through the coil C_2

Q.25. (a) Using Huygens construction of secondary wavelets explain how a diffraction pattern is obtained on a screen due to a narrow slit on which a monochromatic beam of light is incident normally.

(b) Show that the angular width of the first diffraction fringe is half that of the central fringe.

(c) Explain why the maxima at $\theta = \left(n + \frac{1}{2}\right)\frac{\lambda}{a}$ become weaker and weaker with increasing n. *5marks*

OR

(a)

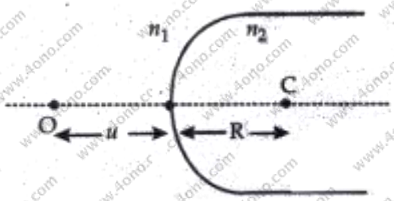

A point objects 'O' is kept in a medium of refractive index $n_1$in front of a convex spherical surface of radius of curvature R which separates the second medium of refractive index n_2 from the first one, as shown in the figure.
Draw the ray diagram showing the image formation and deduce the relationship between the object distance and the image distance in terms of $n_1, n_2$and R

Download More @ www.4ono.com

4ono.com 4ono.com 4ono.com 4ono.com 4ono.com 4ono.com 4ono.com 4ono.com 4ono.com 4ono.com 4ono.com 4ono.com 4ono.com

(b) When the image found formed above acts as a virtual object for a concave spherical surface separating the medium $n_2$from $n_1 (n_2 > n_1)$, draw this ray diagram and write the similar (similar to (a)) relation. Hence obtain the expression for the lens maker's formula. ***5 marks***

Q.26. (a) An electric dipole of dipole moment $\vec{p}$ consists of point charges +q and –q separated by a distance 2a apart. Deduce the expression for the electric field $\vec{E}$ due to the dipole at a distance x from the center of the dipole on its axial line in terms of the dipole moment $\vec{p}$. Hence show that in the limit

$$x >> a, \vec{E} \longrightarrow 2\vec{p}/(4\pi\varepsilon_0 x^3).$$

(b)

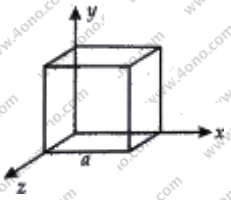

Given the electric field in the region $\vec{E} = 2x\hat{i}$, find the net electric flux through the cube and the charge enclosed by it. *5 marks*

OR

(a) Explain, using suitable diagrams, the difference in the behavior of a (i) conductor and (ii) dielectric in the presence of external electric field. Define the terms polarization of a dielectric and write its relation with susceptibility.

(b)

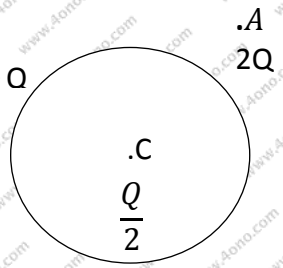

A thin metallic spherical shell of radius R carries a charge Q on its surface. A Point charge $\frac{Q}{2}$ is placed at its center C and another charge + 2Q is placed outside the shell at a distance x from the center as shown in the figure. Find (i) the force on the charge at the center of shell and at the point A, (ii) the electric flux through the shell.

Download More @ www.4ono.com

4ono.com 4ono.com 4ono.com 4ono.com 4ono.com 4ono.com 4ono.com 4ono.com 4ono.com 4ono.com 4ono.com 4ono.com 4ono.com

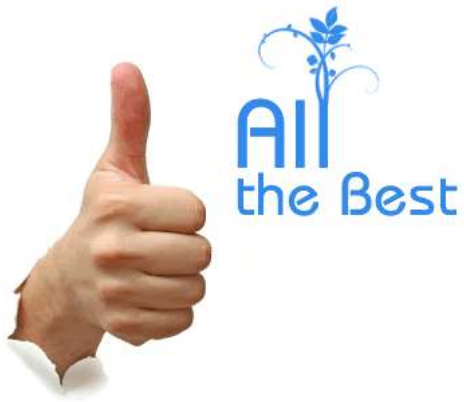

Buy Solution: *http://www.4ono.com/cbse-12th-physics-solved-previous-year-papers/*

Download More @ www.4ono.com