Directions—*(Q. 61–65) In each of the following questions in four out of the five figures, element I is related to element II in the same particular way. Find out the figure in which the element I is* ***not*** *so related to element II.*

61.
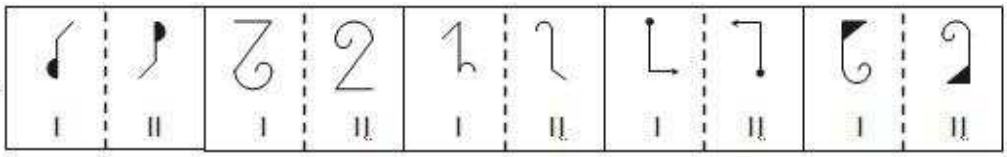

(A) (B) (C) (D) (E)

62.
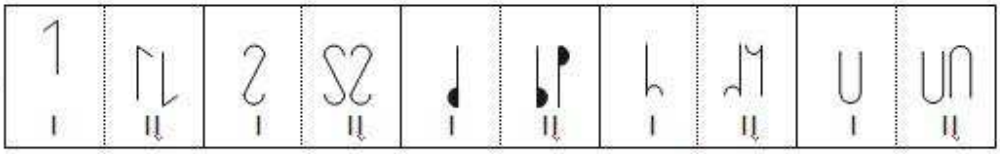

(A) (B) (C) (D) (E)

63.
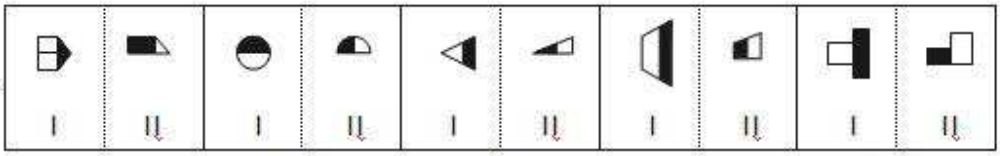

(A) (B) (C) (D) (E)

64.
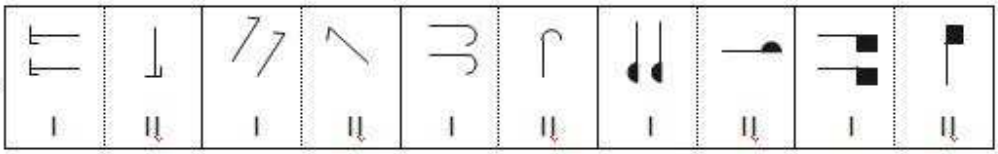

(A) (B) (C) (D) (E)

65.
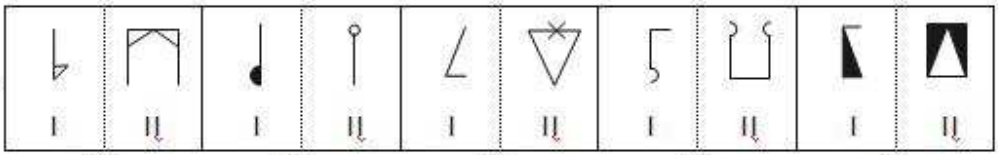

(A) (B) (C) (D) (E)

Directions—(Q. 66–70) In each of the following questions, a related pair of figures is followed by five **lettered** pairs of figures. Select the pair that has a relationship **similar** to that in the **unlettered** pair. The best answer is to be selected from a group of fairly close choices.

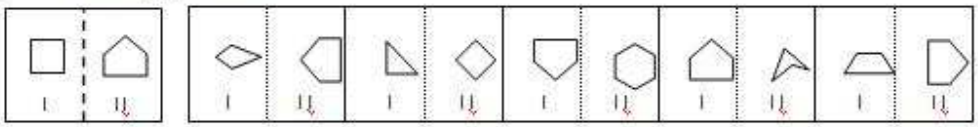

Study the following question—

(A) (B) (C) (D) (E)

In this question element II of unlettered figure is related to the element I of the figure in a certain way. Element II has one side more than the element I. The pair in the figure letter (E) has the same relationship. Therefore, (E) is the answer.

Now solve the following questions—

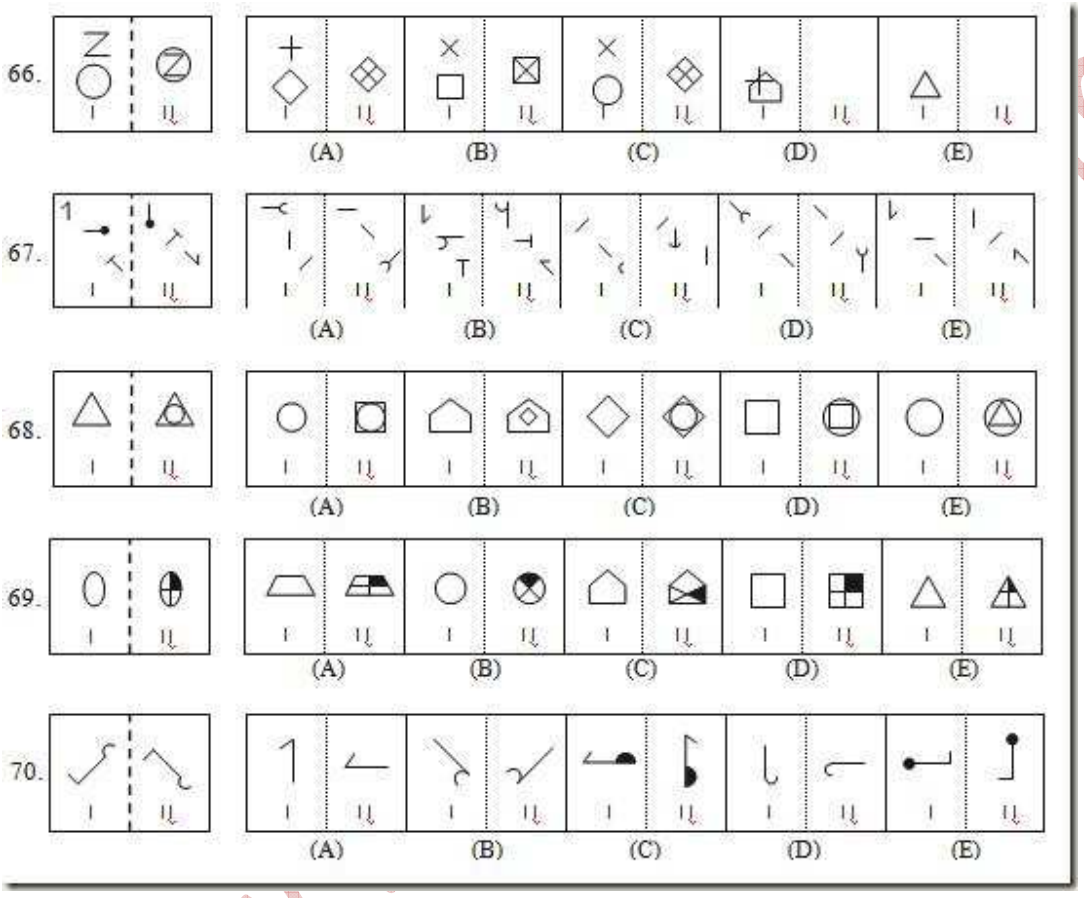

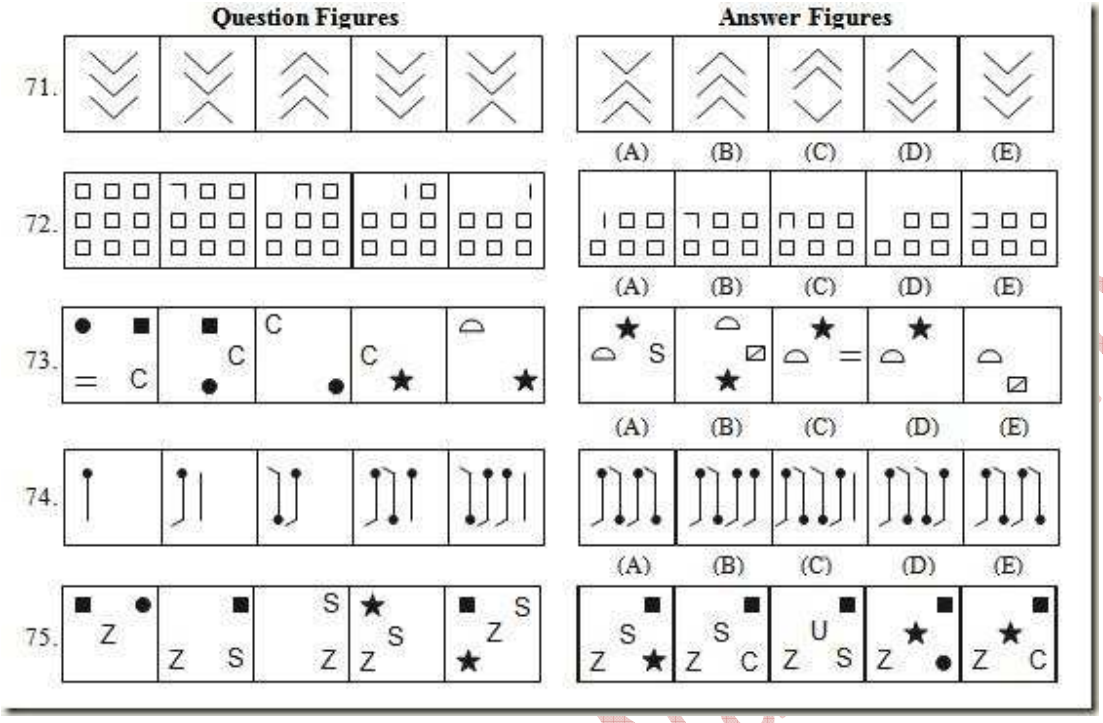

Directions—*(Q. 71–75) In each of the questions given below which one of the five answer figures on the right should come after the problem figures on the left, if the sequence were continued.*

Answers:

61. (C)
62. (E)
63. (B)
64. (D)
65. (B)
66. (B)
67. (A)
68. (C)
69. (D)
70. (E)
71. (B)
72. (C)
73. (A)
74. (D)
75. (E)

www.LatestWalkin.com