# SCHOLASTIC APTITUDE TEST (SAT)_NTSE STAGE-II_19-10-14

1. Which one of the following statements is NOT true about evolution ?
   1. Evolution leads to generation of diverse forms of life.
   2. Time dating and fossil studies help in understanding of evolution.
   3. Evolution is not always progressive series of changes that occur in organism.
   4. Human beings have not evolved form chimpanzees.

2. Which one of the following is known as energy currency of cell ?
   1. Adenosine diphosphate
   2. Adenosine triphosphate
   3. Pyruvate
   4. Glucose

3. An analysis of soil sample revealed 0.1 mg of a pesticide and 1 mg of the same pesticide was found in grains. However in the adipose tissue of birds the concentration was 2 mg. The reason for this is the phenomenon known as
   1. Bio-absorption
   2. Bio-translocation
   3. Bio-magnification
   4. Bio-multiplication

4. Diseases that spr3ead by vectors such as mosquitoes are
   1. Encephalitis and Malaria
   2. Syphilis and AIDS
   3. Tuberculosis and sleeping sickness
   4. Kala-azar and SARS

5. Which one of the following is correct route for passage of sperms ?
   1. Testes — scrotum — vasdeferens — urethra — penis
   2. Scrotum — testes — urethra — vasdeferends — penis
   3. Tetes — vasdeferens — urethra — seminal vesicles
   4. Testes — vasdeferens — urethra — penis

6. Suggest which among the following is NOT a function attributed to endoplasmic reticulum
   1. Detoxification of poisons and drugs
   2. Digestion / egestioin of foreign materials outside the cell
   3. Manufacture of fat and lipid molecules
   4. Biogenesis of membranes

7. In nitrogen cycle, atmospheric nitrogen is fixed by bacteria and converted into ammonia. Ammonia is further converted into other forms of nitrogen . At the end of the cycle it returns to the atmosphere by the process of :
   1. Ammonification
   2. Nitrification
   3. Denitrification
   4. Assimilation

8. Cell organelles that are involved in the waste diposal system of the cell are :
   1. Golgi apparatus.
   2. Lysosomes
   3. Chromosomes
   4. Ribosomes

9. Sequence of events which occure in a reflex action are
   1. Receptor — motor neuron — CNS — sensory neurong — effector muscle
   2. Effector muscle — CNS — sensory nerve — sensory organ
   3. CNS — sensory neuron — motor neuron — effector muscle
   4. Receptor organ — sensory neuron — CNS — motor neuron — effector muslce

10. Movement of food in digestive tract is due to
    1. concentration gradient
    2. secretions
    3. peristalsis
    4. villi

www.examrace.com

11. A pea plant with round green (RRyy) pea seed is crossed another pea plant with wrinkled yellow (rrYY) seeds What would be the nature of seed in the first generation ($F_1$ generation) ?
    1. Round green
    2. Wrinkled green
    3. Wrinkled yellow
    4. Round yellow

12. Some organisms are sensitive to different levels of air pollution and are used as pollution - indicators. Suggest which among the following fits into the category
    1. Fungi
    2.Fresh water algae
    3. Bacteria
    4. Lichens

13. A group of laboratory mice having tails are bred together and their progeny studied. The progeny and again bred them for four successive generations. What do you think would be the nature of the new progeny ?
    1. All mice born will have tails.
    2. All mice born will have no tails.
    3. The ratio of tail less to tailed mice will be 1 : 3
    4. The ratio of tail less to tailed mice will be 1 : 4

14. Which of the following statements is **NOT** correct ?
    1. Tendons are tissues with great strength and flexibility
    2. Bones are connected to each other by tendons
    3. Cartilage smoothens bone surface at joints
    4. Tendons connect muslces to bones

15. Which of the following are the correct examples of matter ?
    1. Glass bottle, water and noise
    2. Air, wood and vacuum
    3. Silver foil, hot air and chalk
    4. Sand, oxygen and light flash

16. Two identical beakers labeled as (X) and (Y) contain 100 $cm^3$ of water each at 20ºC . To the water in the beaker (X) 100 g of water at 0ºC was added and stirred to mix thoroughly.To the beaker (Y) 100g of ice at 0ºC was added and stirred till it melten into water. The water in the beaker (Y) will be
    1. hotter than water in beaker X
    2. Colder than water in beaker X
    3. heavier than water in beaker X
    4. lighter than water in beaker X

17. At 283 K a saturated solution of solid X can be prepared by dissolving 21.0g of it in 100 g of water.The maximum amount of X which can be dissolved in 100 g of water at 313 K is 62.0 g. An attempt is made to dissove 50.0 g of X in 100g of water at 313 K.
    A. All the 50.0 g of X will dissove at 313 K.
    B. At 313 K 29.0 g of X will remain undissoved
    C. Solubility of X decreases with increases of temperature
    D. On cooling the solution of X from 313 K to 283 K more than 21.0 g of X will crystallize out.
    Which of the above statements are correct ?
    1. A and B
    2. A and D
    3. B and C
    4. A,C and D

18. Two elements A and B contain 13 and 8 protons respectively. If the number of neutrons in them happen to be 14 and 8 respectively ; the formula unit mass for the compound between And B unit would be :
    1. 43
    2. 75
    3. 102
    4. 112

19. The reaction of burning of carbon in oxygen is represented by the equation:
    $C_{(s)} + O_{2(g)} \longrightarrow CO_{2(g)}$ + Heat + Light
    When 9.0 g of solid carbon is burnt in 16.0 g of oxygen gas, 22.0g of carbon dioxide is produced.The mass of carbon dioxide gas formed on burning of 3.0g of carbon in 32.0 g of oxygen would be (Note : atomic mass of C = 12.0 u, O = 16.0u)
    1. 6.60 g
    2. 7.33 g
    3. 8.25 g
    4. 11.00g

20. An atom of an element (X) has its K, L and M shells filled with some electrons. It reacts with sodium metal to form a compound NaX. The number of electrons in the M shell of the atom (X) will be
1. Eight 2. Seven 3. Two 4. One

21. Oxygen gas reacts with hydrogen to produce water. The reaction is represented by the equation :
$O_2(g) + H_2(g) \longrightarrow H_2O(g)$
The above reaction is an exampleof
(a) Oxidation of hydrogen (b) Reduction of oxygen
(c) Reduction of hydrogen (d) Redox reaction
1. (a), (b) and (c) 2. (b), (c) and (d) 3. (a), (c) and (d) 4. (a), (b) and (d)

22. Match the items of Column I with the items of the Column II

| Column I | Column II |
|---|---|
| a) $NH_4OH + CH_3COOH \rightarrow CH_3COONH_4 + H_2o$ | (i) Thermal decomposition |
| b) $2AgBr \rightarrow 2Ag + Br_2$ | (ii) Thermit reaction |
| c) $ZnCO_3 \rightarrow ZnO + CO_3$ | (iii) Photochemical reaction |
| d) $2Al + Fe_2O_3 \rightarrow 2Fe + Al_2O_3$ | (iv) Neutralization reaction |

(1) (d) ii (c) iv (b) i (a) iii (2) (c) i (a) ii (c) iii (d) iv
(3) (b) ii (d) i (a) iii (c) iv (4) (a) iv (b) iii (c) i (d) ii

23. Which of the following represents the correct order of the acidic strength for equimolar aqueous solutions of HCl, $H_2SO_4$, $NH_4OH$ and NaOH
1. $HCl < NH_4OH < NaOH < H_2SO_4$ 2. $NH_4OH < NaOH < H_2SO_4 < HCl$
3. $HCl < H_2SO_4 < NH_4OH < NaOH$ 4. $NaOH < NH_4OH < HCl < H_2SO_4$

24. Metals like sodium, potassium calcium and magnesium are extracted by electrolysis of their chlorides in molten state. These metals are not extracted by reduction of their oxides with carbon because
a) reduction with carbon is very expensive
b) carbon readily makes alloys with these metals.
c) carbon has less affinity for oxygen
d) carbon is a weaker reducing agent than these metals.
1. (a) and (b) 2. (b) and (c) 3. (c) and (d) 4. (d) and (a)

25. A hydrocarbon has a molecular formula as $C_6H_{12}$ . It does not react with hydrogen to give $C_6H_{14}$ nor does it react with chlorine to give $C_6H_{12}Cl_2$ . The hydrocarbon $C_6H_{12}$is ]
a) A saturated hydrocarbon
b) An unsaturated hydrocarbon
c) An open chain hydrocarbon
d) A cyclo-alkane
1. (a) and (b) 2. (c) and (d) 3. (d) and (b) 4. (a) and (d)

26. An organic compound is a clear liquid having a molecular formula $C_4H_8O$. It has an open chain structure. Without any carbon-carbon double bond. The compound can be
a) an alcohol b) an ester c) an aldehyde d) a ketone
1. (a) and (b) 2. (c) and (d) 3. (b) and (d) 4. (d) and (a)

27. An element with atomic number 17 is placed in the group 17 of the long form periodic table. Element with atomic number 9 is placed above and with atomic number 35 is placed below it. Element with atomic number 16 is placed left and with atomic number 18 is placed right to it.
Which of the following statements are correct .
a) Valency of the element with atomic number 18 is zero.
b) Elements with same valency will have atomic number 16,17 and 18.
c) Valency of elements with atomic number 9,17 and 35 is one.
d) Element with atomic number 17 is more electronegative that element with atomic numbers 16 and 35
1. (a), (b) and (c) 2. (a), (c) and (d) 3. (b), (c) and (d) 4. (a) , (b) and (d)

www.examrace.com

28. A car is moving with a constant speed of 70 km/h. Which of the following statements is correct ?
(1) The acceleration of the car is definitely zero.
(2) The car has an acceleration only if it is moving along a curved path
(3) The car may have an acceleration even if it is moving along a straight path
(4) The car may not have an acceleration even if it is moving along a curved path

29. A box of mass 20 kg is pushed along a rough floor with a velocity 2 m/s and then let go. The box moves 5 m on the floor before coming to rest. What must be the frictional force acting on the box ?
(1) 4 N (2) 2 N (3) 20 N (4) 8 N

30 Two objects, one 4 times as massive as the other, are approching each other under their mutual graitational attraction. When the sepration between the objects is 100 km, the acceleration of the lighter object is 1 $m/s^2$. When the separation between them is 25 km, the acceleration of the heavier object is
(1) $1m/s^2$ (2) $2m/s^2$ (3) $8m/s^2$ (4) $4m/s^2$

31. A spring balance measures the weight of an object in air to be 0.1 N. It shows a reading of 0.08 N when the object is completely immersed in water. If the value of acceleration due to gravity is $10m/s^2$ the volume of the object is
(1) 20 $cm^3$ (2) 80 $cm^3$ (3) 200 $cm^3$ (4) 2 $cm^3$

32. A force of 10 N is applied on an object of mass 1 kg for 2 s, which was initially at rest. What is the work done on the object by the force?
(1) 200 J (2) 20 J (3) 16 J (4) 180J

33. Stethoscope of doctors for finding quality, strength and frequency of human heart beat is based on the principle of
(1) SONAR (2) Reverberation (3) Multiple reflection (4) Echo

34. A ray of light is incident in medium 1 on a surface that separates medium 1 from medium 2. Let $v_1$ and $v_2$ represent the velocity of light in medium 1 and medium 2 respectively. Also let $n_{12}$ and $n_{21}$ represent the refractive index of medium 1 with respect to medium 2 and refractive index of medium 2 with respect to medium 1, respectively. If *i* and *r* denote the angle of incidence and angle of refraction, then-

(1) $\frac{\sin i}{\sin r} = n_{21} = \frac{v_1}{v_2}$ (2) $\frac{\sin i}{\sin r} = n_{21} = \frac{v_2}{v_1}$ (3) $\frac{\sin i}{\sin r} = n_{12} = \frac{v_1}{v_2}$ (4) $\frac{\sin i}{\sin r} = n_{12} = \frac{v_2}{v_1}$

35. A convex lens has a focal length of 0.5 m. It has to be combined with a second lens, so that the combination has a power of 1.5 diopter. Which of the following could be the second lens?
(1) A concave lens of focal length 2 m.
(2) Another convex lens of focal length 0.5 m.
(3) A concave lens of focal length 0.5 m.
(4) A convex lens of focal length 2 m.

36. Which of the following statement is correct ?
(1) A person with myopia can see nearby objects clearly
(2) A person with hypermetropia can see nearby objects clearly
(3) A person with myopia can see distant objects clearly
(4) A person with hypermetropia can not see distant objects clearly

37. Consider two conducting plates A and B between which the potential difference is 5 volt, plate A being at a higher potential. A proton and an electron are released at plates A and B respec tively. The 2 particales then move towards the opposite plates- the proton to plate B and the electron to plate A. Which one will have a larger velocity when they reach their respective destination plates ?
(1) Both will have the same velocity.
(2) The electron will have the larger velocity.
(3) The proton will have the larger velocity.
(4) None will be able to reach the destination point.

www.examrace.com

38. Which one of the statement best describes the nature of the field lines due to a bar magnet?
(1) Field lines start from the north pole and end on the south pole. Any number of field lines can pass through a point.
(2) Field lines start from the north pole and end on the south pole. Only one field line passes through a point.
(3) Field lines are continuous lines passing inside and outside the magnet. Only one field line passes through a point.
(4) Field lines are continuous lines passing inside and outside the magnet. Any number of field lines can pass through a point.

39. Which of the following statements is correct?
(1) AC generator generates a higher voltage
(2) DC generator generates a higher voltage
(3) AC generator has a permanent magnet whereas a DC generator has an electromagnet
(4) There is a split-ring commutator in a DC generator but not in an AC generator

40. A star produces its energy through the process of
(1) Nuclear fusion
(2) Chemical reaction
(3) Nuclear fission
(4) Gravitational atraction between different parts of the star.

**41.** $\phi$ is an acute angle such that $\tan\phi = 2/3$ then evaluate

$$\left(\frac{1+\tan\phi}{\sin\phi+\cos\phi}\right)\cdot\left(\frac{1-\cot\phi}{\sec\phi+\operatorname{cosec}\phi}\right)$$

(1) $-\frac{1}{5}$ (B) $-\frac{4}{\sqrt{13}}$ (C) $\frac{1}{5}$ (D) $\frac{4}{\sqrt{13}}$

**42.** Value of the expression :

$$\frac{1}{\sqrt{11-2\sqrt{30}}}-\frac{3}{\sqrt{7-2\sqrt{10}}}-\frac{4}{\sqrt{8-4\sqrt{3}}}$$

(1) $\sqrt{30}$ (2) $2\sqrt{10}$ (3) 1 (4) 0

**43.** The minumum value of the polynomial $p(x) = 3x^2 - 5x + 2$ is

(1) $-\frac{1}{6}$ (2) $\frac{1}{6}$ (3) $\frac{1}{12}$ (4) $-\frac{1}{12}$

**44.** For the equation $|x|^2 + |x| - 6 = 0$
(1) Three are four roots
(2) the sum of the roots is – 1
(3) the product of the roots is –4
(4) the product of the roots is –6

**45.** In $\Delta ABC$, D is a point on BC such that 3BD = BC. If each side of the triangle is 12 cm, then AD equals

(1) $4\sqrt{5}$ (2) $4\sqrt{6}$ (3) $4\sqrt{7}$ (4) $4\sqrt{11}$

**46.**

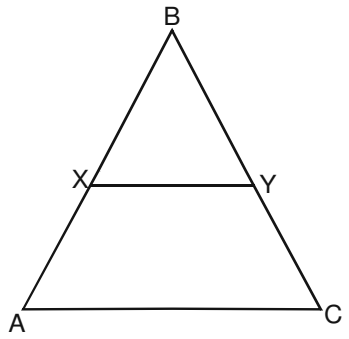

In DABC, $\overline{XY}$ is paralled to $\overline{AC}$ and divides the triangle into the two parts of equal area. Then the $\frac{AX}{AB}$ equals

(1) $\frac{\sqrt{2}+1}{2}$ (2) $\frac{2-\sqrt{2}}{2}$ (3) $\frac{2+\sqrt{2}}{2}$ (4) $\frac{\sqrt{2}-1}{2}$

**47.** P is point in the interor of an equilateral triangle with side a units. If $P_1$, $P_2$ and $P_3$ are the distance of P form the three sides of the triangle, the $P_1 + P_2 - P_3$

(1) equals $\frac{2a}{3}$ units

(2) equals $\frac{a\sqrt{3}}{2}$ units

(3) is more than a unit

(4) Cannot be determined unless the location of P is specified

**48.** In how many ways can given square be cut into two congruent

(1) Exactly 4 (2) Exactly 8 (3) Exactly 12 (4) More than 12

**49.** In how many ways can you position 6 into ordered summars ? [For exp, 3 can be positioned into 3 ways as 1 + 2, 2 + 1, 1 + 1 + 1]

(1) 27 (2) 29 (3) 31 (4) 33

**50.** The no integers n (<20) for which $n^2 - 3n + 3$ is a perfect square is

(1) 0 (2) 1 (3) 2 (4) 3

**51.** For positive x and y, the LCM is 225 and HCF is 15 There.

(1) is exactly one such pair (2) are exactly two such pair

(3) are exactly three such pair (4) are exactly four such pair

**52.**

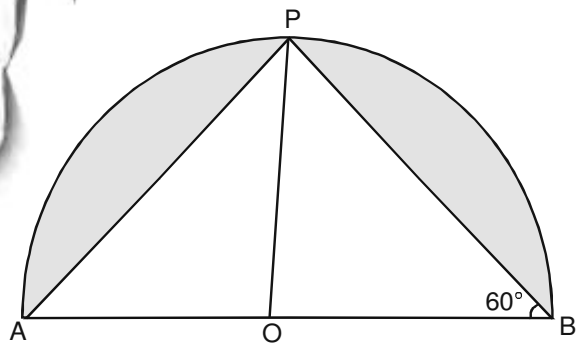

in the figure, a semicircle with centre O is drawn on AB. The ratio of the larger shaded area t othe smaller shaded area is.

(1) $\frac{4\pi - 2\sqrt{3}}{2\pi - 2\sqrt{3}}$ (2) $\frac{4\pi - 3\sqrt{3}}{3\pi - 3\sqrt{3}}$ (3) $\frac{4\pi - 3\sqrt{3}}{2\pi - 3\sqrt{3}}$ (4) $\frac{3\pi - 2\sqrt{3}}{2\pi - 2\sqrt{3}}$

**53.** In $\Delta ABC$, angle B is obtuse. The smallest circle which covers the triangle is the

www.examrace.com

(1) Circumcircle (2) Circle with AB as diameter

**54.** Which of the following can be expressed as the sum of square of two positive integers, as well as three positive integers ?

(1) 75 (2) 192 (3) 250 (4) 100

**55.** If P is a point inside the scalene triangle ABC such that $\Delta$APB, $\Delta$BPC and $\Delta$CPA have the same area then P must be

(1) in centre of $\Delta$ABC (2) circumcentre of $\Delta$ABC
(3) centroid of $\Delta$ABC (4) orthocentr of $\Delta$ABC

**56.** If the line segment joining the midpoint of the consecutive side of quadrilateral ABCD form a recatangle then ☐ ABCD must be

(1) rhombus (2) square (3) kite (4) all of the above

**57.** $C_1$ and $C_2$ are two circle in a plane. If N is the total number of common triangle then which of the following is wrong

(1) N = 2 when $C_1$ and $C_2$ interset but do not touch
(2) N = 4 when $C_1$ and $C_2$ are disjoint
(3) when $C_1$ and $C_2$ touch then N must be 3
(4) N can never be more than 4

**58.** The side of a triangle are of length 20, 21 and 29 units. The sum of the lengths of altitude will be

(1) $\frac{1609}{29}$ (2) 49 nits (3) $\frac{1609}{21}$ unit (4) 40 units

**59.** If a,b, c be the 4th, 7th and 10th term of an AP respectively then the sum of the roots of the equation $ax^2 - 2bx + c = 0$

(1) $-\frac{b}{a}$ (2) $-\frac{2b}{a}$ (3) $\frac{c+a}{a}$ (3) can not be determined unless some more information is given about the AP

**60.** PQRS is a smallest square whose vertices are an the opposite sides of the square ABCD. The ratio of the area of square ABCD. The ratio of the area of ☐ PQRS to ☐ABCD is

(1) 1 : 2 (2) 1 : $\sqrt{2}$ (3) 1 : 3 (4) 2 : 3

61. Consider the following events related to the French Revolution and identify the correct chronological response from the options given thereafter:

a. Convocation of Estates General
b. Storming of the Bastille
c. Peasant revolts in the countryside
d. Third Estate forms National Assembly

(1) a, c, d, b (2) d, b, c, a (3) a, d, b, c (4) b. a, c, d

62. Consider the following statements and identify the correct response from the options given thereafter:

a. The colonies in the Caribbean were important suppliers of tobacco, indigo, sugar and coffee.
b. The slave trade began in the 15th century.
c. French port cities like Bordeaux and Nantes owed their economic prosperity to the flourishing slave trade.
d lavery was finally abolished in the French colonies in 1848.

(1) a, c, d (2) a, b, d (3) b. c, d (4) b. c, a

63. Match the List-I with List-II and select the 6: correct response from the options given thereafter:
List I
I. Liberals
II. Radicals
Ill. Conservatives
IV. Socialists
List II
a. Government to be based on the majority of country's population
b. The past has to be respected and change has to be brought about through a slow process
c. Property to be controlled by society as a whole
d. Men of property mainly should have the right to vote
(1) I-c, II-b, III-a, IV-d (2) I-b, II-d, III-a, IV-c
(3) I-a, II-b, III-c, IV-d (4) I-d, II-a, III-b, IV-c

64. Consider the following statements and identify the correct response from the options given thereafter:
Statement I: azism became a mass movement after the Great Depression.
Statement II; After 1929, banks collapsed and businesses shut down, workers lost their jobs and the middle classes were threatened with destitution.
(1) Statement I is false and Statement II is true
(2) Statement J is true and Statement II is false
(3) Both Statement I and Statement II are true and Statement II is the correct explanation of Statement I
(4) Both Statement I and Statement II are true but Statement II is not the coneet explanation of Statement I

65. Consider the following statements and j identify the correct response from the options given thereafter:
Satement I: According to the Criminal Tribes Act of 1871, nomadic pastoralists were forced to tive only in notified village settlements
Statement II: Colonial state wanted to transform all grazing lands into cultivated farms .
1. Statement I is false and Statement II is true
2. Statement I is true and Statement II is false
3. Both Satement I and Statement II are true and Statement II is the correct expfanation of Statement 1
4. Both Statement 1 and Statement II are true but Statement II is not the correct explanation of Statement I

66. Match the List-I with List-II and select the correct response from the options given thereafter:

| List I | List II |
|---|---|
| a) The British government established monopoly in opium trade in Bengal. | 1. 1780s |
| b) The British government exported 50,000 chests of opium from Bengal annually. | 2. 1820s |
| c) Opium production in British occupied territories declined rapidly. | 3. 1870 |
| d) Village headmen started paying peasants for producing opium in advance. | 4. 1773 |

1. a-2, b-3, c-4, d-1 2. a-4, b-3, c-2, d-1 3. a-3, b-2, c-1 d-4 4. a-I, b-2, c-4, d-3

67. Consider the following statement and identify thecorrect response from the options given thereafter :
a) Cricket, in Victorian England, was an all season leisure game for aristocrats.
b) The captain of the team was traditionally a batsman in Victorian England as amateurs played only as batsmen
c) Len Hutton was the first professional Yorkshire batsman to lead the English test team.
d) Ther was a clear social hierarchy between the batsmen and the bowlers in Victorian England
(1) a, b and c (2) a, b and d (3) a, c, and d (4) b, c and d

www.examrace.com

68. Consider the folloing statements and identify the correct response from the options given thereafter :
Statement I : Campaign for dress reforms by women started with the development of the suffrage movement.
Statement II : Dress reform emphasized differences between men and women and established the status of women as obedient and dutiful.
(1) Statement I is false & statement II is true.
(2) Statement I is true & statement II is false
(3) Both Statement I and Statement II are true and Statement II is the correct exphanation of Statement I
(4) Both Statement I and Statement II are true but Statement II is not the correct explanation of Statement I

69. Consider the following statements and identify the correct response from the options given thereafter:
Statement I: Schools became an imp0rtant place for political and cultural hattles in Vietnam under the French rule.
Statement II: Teachers did not blindly follow the curriculum but sometimes modified the text and criticized what was stated.
(1) Statement I is faJse and Statement II is true
(2) Statement I is true and Statement II is false
(3) Both Statement I and Statement II are true and Statement II is the correct explanation of Statement I
(4) Both Statement I and Statement II are true but Statement II is not the correct explanation of Statement 1

70. Consider the folloing statements and identify the correct response from the options given thereafter:
Statement I: In 1921. as the NonnCooperation movement spread. houses of talukdars were looted and merchants were attacked,
Statement II: Mahatma Gandhi had declared that tax was not to be paid and land was to be redistributed amongst the poor.
(1) Statement I is false and Statement n is true
(2) Statement I is true and Statement II is false
(3) Both Statement I and Statement II are true and Statement II is the correct explanation of Statement I
(4) Both Statemet1t I and Statement II are true but Statement II is not the correct explanation of Statement I

71. Consider the following statements and identify the correct response from the options given thereafter:
Statement I: In Victorian Britain, the upper classes - the aristocrats and the bourgeoisie - preferred things produced by machine.
Statement II: Machine goods were mass produced and were easily available.
(1) Statement I is false and Statement II is true
(2) Statement I is true and Statement II is false
(3) Both Statement I and Statement II are true and Statement II is the correct explanation of Statement I
(4) Both Statement I and Statement II are true but Statement II is not the correct explanation of Statement I

72. Consider the following statements and identify the correct response from the options given thereafter:
Statement I: In the 19th century, London was a colossal city.
Statement II: London had many large factories.
(1) Statement I is false and Statement II is true
(2) Statement I is true and Statement II is false
(3) Both Statement I and Statement II are true and Statement II is the correct explanation of Statement I
(4) Both Statement I and Statement II are true but Statement II is not the correct explanation of Statement I

www.examrace.com

73. Consider the statement given below and select the correct explanation from the responses given thereafter:
People of depressed classes found it difficult to find housing in Bombay during the late nineteenth century.
(1) Bombay had a mere 9.5 square yards average space per person.
(2) Wages of depressed clas es were usually less than that of others.
(3) Most people of depressed classes were kept out of chawls.
(4) People belonging to the depressed classes had fixed space allotted per family.

74. Consider the statement given below and select the correct explanation from the responses given thereafter:
In 1878 the Vernacular Press Act was passed.
(1) Englishmen criticized the printed matter objectionable to the Government.
(2) After the Revolt of 1857 the British wanted to clamp down the Indian press.
(3) British rule needed to be celebrated by journals and paper .
(4) ationalist newspapers grew in numbers and needed to be c.ontrolled.

75. By the 18th centuryt which of the following commodities were produced on large plantation in America by lave labour and exported to other countries.
(1) Grains such as wheat and barley
(2) Tropical fruits such as bananas and oranges
(3) Animal products such as wool and beef
(4) Cash crops such as sugar and cotton

76. My stems are succulent, my leaves are mostly thick
In which category of the following vegetation type I am largely found?
(1) Tropical deciduous forest
(2) Montane forest
(3) Tropical thorn forest and scrobs
(4) Mangrove forest

77.

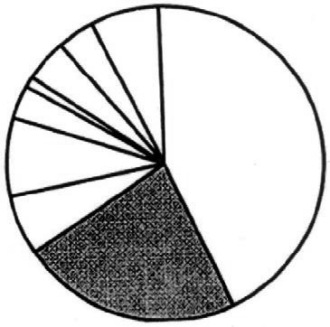

The following diagram shows the general land use category in India. Identify the shaded category .

(1) Net sown area
(2) Forest
(3) Current Fallow
(4) Barren and waste land

78. Assertion (A): Since 1981. growth rate of population in India has started declining gradually
Reason (R): Birth rate is declining Select the correct option from the given alternatives
1. Both A and R are true but R is not the correct explanation of A.
2. Both A and R are false.
3. A is false and R is true.
4. Both A and R are true and R is the correct explanation of A.

79. Which of the following diagram shows th approximate relief of India around, 200N latitude from Daman to Bhubaneswar ?

(1)
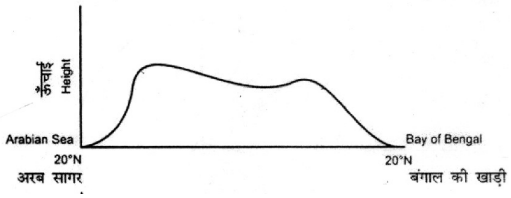


(2)
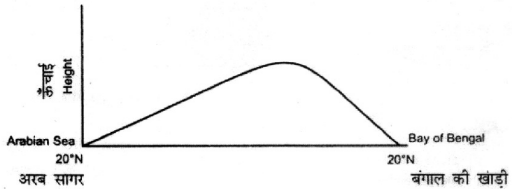


(3)
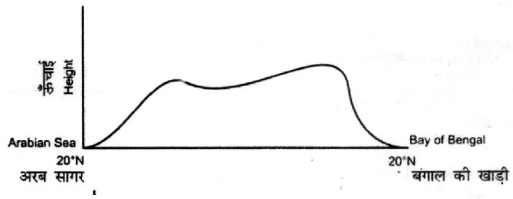


(4)
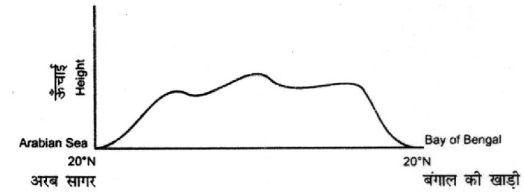


80. Identify the right pair from the following:

| Place | Source of Energy |
|---|---|
| A. Ennore | 1. Nuclear |
| B. Rawat Bhata | 2. Thermal |
| C. Kopili | 3. Hydor electric |
| D. Na arcoil | 4. Wind |

(1) A-4, B-2, C-3, D-1 (2) A-1, B-3, C-2, D-4 (3) A-2, B-1, C-3, D-4 (4) A-2, B-1, C -4, D-3

81. The peninsular part of India experience peak summers earlier than northern India
(1) Due to apparent northward movement of the sun, th global heat belts shift northwards.
(2) Cold waves from central Asia weeps through the northern plains during that time.
(3) There is less rainfall in the peninsular India during that time.
(4) Clouds do not form in those months.

82. National Highway-7 is the longest national highway in India, which traverses between Varanasi and Kanya Kumari. Identify the places onroute from North to South.
(1) Nagpur - Jabalpur - Bangalore - Hyderabad - adurai
(2) Jabalpur - agpur - Hyderabad - Bangalore - Madurai
(3) Jabalpur - agpur - Bangalore - Hyderabad - lvladurai
(4) Nagpur - Jabalpur - Hyderabad - Bangalore - Madurai

83.

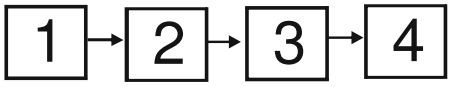

The process of manufacturing of cotton garment is depicted in the following flow diagram. Identify the correct sequence.

a. Dyeing and finishing
b. Fiber production
c. Garment manufacture
d. Weaving

(1) 1b, 2a, 3c, 4d (2) 1b, 2d, 3c, 4a (3) 1b, 2d, 3a, 4c (4) 1b, 2a, 3d, 4c

84. Match the fresh water lakes on the map of India (I, II, III, IV) with their respectiv names.
A. Bhimtal
B. Loktak
C. Barapani
D. Dallake

(1) A-III, B-II, C-I, D-IV (2) A-IV, B-III, C-II, D-I (3) A-III, B-I, C-II. D-IV (4) A-IV, B-III, C-I, D·II

85. A major line of latitude that passes through ~ Mizoram also passes through hich one of the following state _____ .

(1) Nagaland (2) Odisha (3) Bihar (4) Jharkhand

86. Observe the following graph of a particular place. It is situated at an altitude of 224 meters above Mean Sea Level and at latitude 26°18'N

Identify the type of natural vegetution most likely to be found in this place

(1) Montane forest (2) Mangrove forest
(3) Tropical thorn forest (4) Tropical evergreen forest

87. Identify the state from given names which has all the following characteristics
A. Its annual rainfall is 200-400 cm
B. Most of the area is covered under with alluvial soil
C. Rice is the predominant crop of this state

(1) Punjab (2) Assam (3) Odisha (4) TamilNadu

88. With the help of given map identify the dates of advancing Mon oon in India.

(1) I- 1 June -10 June ; III - 15 July (2) I-1 June; II- 10 June ; III - 1 July
(3) I- 15 June; II- 15 July; III- 15 August (4) I- 15 July; II- 10 June; III - 1 June

89. Match the places with altitude

| **Column I** (Altitude in meters abon Mean Sea Level) | **Column II** (Place) |
|---|---|
| I. 1461 | A. Nagpur |
| II. 6 | B. Shillong |
| III. 224 | C. Jodhpur |
| IV. 312 | D . Kolkata |

(1) I-D, II-A, III-C, IV-B (2) I-C, II-A, III-B, IV-D (3) I-B, II- D, III-C, IV-A (4) I-B, II-A, III-C, IV-D

90. What as the local time in Tokyo situated at 139°45' East longitude, when the President of India was hoisting the Indian National Flag in the presence of Japanese Prime Minister at 10 a.m. in New Delhi? The viewer in Japan were watching live telecast of this event.

(1) 6.11 a.m. (2) 1.49 a.m. (3) 2.49 a.m. (4) 1.49 p.m.

www.examrace.com

91. The following statements are about democracy in the contemporary world.
A. Democracy expanded throughout the 20th century.
B. Democracy did not spread evenly throughout the world.
C. All the member states of the International Monetary Fund (IMF) are democracies.
D. All the pennanent members of the United Nations Security Council are democracies.
(1) A and B (2) A, B and C (3) A, B and D (4) B. C and D

92. Match the following :
A. Abraham
B. Mahatma Gandhi
C. Dr. B. R. Ambedkar
D. Jawahatlal Nehru
(i) How long shall we continue to deny equality in our social and economic life'? If we continue to deny it for long, we will do so only by putt1ng our political democracy in peril.
(ii) Democracy is 'govern-ment of the people. by the people and for th p oplc'.
(iii) The ervice of India means the service of the million who suffer. It means e ending of poverty and ignorance: and disease and inequality of opportunity
(iv) I shall work for an India in which ... all communities shall live in perfect harmony. There can be no room in such an India for the curse of untouchability.
(1) A-II, B-I, C-IV, D-III (2) A-II, B-IV, C-I, D-II (3) A-I, B-III, C-IV, D-II (4) A-I, B-II, C-III, D-IV

93. Parliament of India consists of
(1) Rajya Sabha and Lok Sabbs
(2) President, Rajya Sabha and Lok Sabha
(3) Election Commission, Rajya Sabha and LokSabha
(4) President, Election Commission. Rajya Sabha and Lok Sabha

94. Which of the following is not a feature of a 9, democratic form of government?
(1) Majority rule (2) Rights of minoriti s
(3) Universal adult franchise (4) Majoritarianism

95. Which of the following institutions have reserved seats for women?
A. Lok abha
B. Rajya Sabha
C. Legislative Assemblies
D. Municipalities
E. Panchayats
(1) A, C, D, E (2) B, C, D, E (3) D and E (4) E only

96. The following are major changes that occurred in agriculture in the post-Independent India.
A. Use of high yielding variety (HYV) seeds
B. Introduction of Genetically modified (OM) crops
C. Application of chemical fertilizers and pesticides
D. Organic fanning
Which of the above signifies Green Revolution of late 1960s and 1970s?
(1) A and B (2) B and (3) A and C (4) B and D

97. Information relating to which of the folowing aspects are used to detennine the human development in a country?
(1) Halth, education and poverty
(2) Inequality, health and education
(3) Health, education and income
(4) Women's health, education and income

98. A father in a farm produces 100 kg of padd ' in one acre of land, during every ea. on. One year, hi son joined him in farming. Which of th following definitely indicates disguised unemployment ?
(1) Output remains at 100 kilogram
(2) Output increa ed to 150 kilogram
(3) Output increa ed to 200 kilograms
(4) Output increased to 250 kilograms

www.examrace.com

99. How membership in a Self Help Group helps a poor rural woman?
(1) Facilitates her how to help herself in daily work.
(2) To work together in factones and get regular employment
(3) To overcome the problem of lack of collateral as borrowing is based on the group.
(4) To get free money from the government.

100. Though consumers in India has the right to information about the product he/she purchases, which of the following aspects of a product, the producer need not inform the consumer ?
(1) Dat of production
(2) Date of expiry
(3) Addres of the producer
(4) The production proces

Exam Race

# ANSWER KEY

| Ques. | 1 | 2 | 3 | 4 | 5 | 6 | 7 | 8 | 9 | 10 | 11 | 12 | 13 | 14 | 15 |
|---|---|---|---|---|---|---|---|---|---|---|---|---|---|---|---|
| Ans | 4 | 2 | 3 | 1 | 4 | 2 | 3 | 2 | 4 | 3 | 4 | 4 | 1 | 2 | 3 |
| Ques. | 16 | 17 | 18 | 19 | 20 | 21 | 22 | 23 | 24 | 25 | 26 | 27 | 28 | 29 | 30 |
| Ans | 2 | 2 | 3 | 4 | 2 | 4 | 4 | 4 | 3 | 4 | 2 | 2 | 2 | 4 | 4 |
| Ques. | 31 | 32 | 33 | 34 | 35 | 36 | 37 | 38 | 39 | 40 | 41 | 42 | 43 | 44 | 45 |
| Ans | 4 | 1 | 3 | 1 | 1 | 1 | 2 | 3 | 4 | 1 | 1 | 4 | 4 | 3 | 3 |
| Ques. | 46 | 47 | 48 | 49 | 50 | 51 | 52 | 53 | 54 | 55 | 56 | 57 | 58 | 59 | 60 |
| Ans | 2 | 2 | 4 | 3 | 3 | 2 | 3 | 1 | 3 | 3 | 4 | 3 | 1 | 3 | 1 |
| Ques. | 61 | 62 | 63 | 64 | 65 | 66 | 67 | 68 | 69 | 70 | 71 | 72 | 73 | 74 | 75 |
| Ans | 3 | 1 | 4 | 3 | 4 | 2 | 4 | 2 | 3 | 2 | 1 | 2 | 3 | 2 | 4 |
| Ques. | 76 | 77 | 78 | 79 | 80 | 81 | 82 | 83 | 84 | 85 | 86 | 87 | 88 | 89 | 90 |
| Ans | 3 | 2 | 4 | 1 | 3 | 1 | 2 | 3 | 3 | 4 | 3 | 2 | 1 | 3 | 4 |
| Ques. | 91 | 92 | 93 | 94 | 95 | 96 | 97 | 98 | 99 | 100 | | | | | |
| Ans | 1 | 2 | 2 | 4 | 3 | 3 | 3 | 1 | 3 | 4 | | | | | |

www.examrace.com