PDF brought to you by ResPaper.com

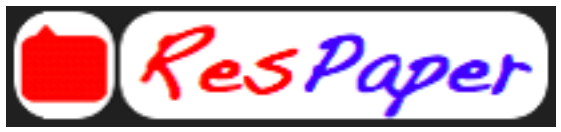

ICSE 2010 : SCIENCE Paper 1 (Physics)

Answer key / correct responses on:

Click link: http://www.respaper.com/icse/255/340/3665.pdf

Other papers by ICSE : http://www.respaper.com/icse/

Upload and share your papers and class notes on ResPaper.com. It is FREE!
ResPaper.com has a large collection of board papers, competitive exams and entrance tests.

http://www.respaper.com/

SCIENCE (PAPER–1)

Physics

(One hour and a half)

Answers to this Paper must be written on the paper provided separately.

*You will **not** be allowed to write during the first 15 minutes.*

This time is to be spent in reading the Question Paper.

The time given at the head of this Paper is the time allowed for writing the answers.

---

*Section I is compulsory. Attempt **any four** questions from Section II.*

The intended marks for questions or parts of questions are given in brackets [ ].

SECTION - I (40 MARKS)

(Attempt ALL Questions)

Question 1.

(*a*) Name the device used for measuring :

(*i*) mass

(*ii*) weight. [2]

(*b*) A boy weights 360 N on the earth

(*i*) What would be his approximate weight on the moon ?

(*ii*) What is the reason for your answer ? [2]

(*c*) A body is acted upon by a force. State *two* conditions under which the work done could be zero. [2]

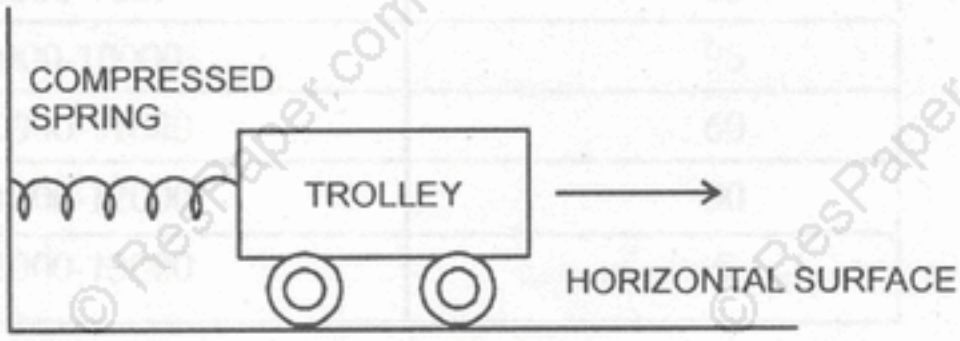

(*d*) A spring is kept compressed by a small trolley of mass 0.5 kg lying on a smooth horizontal surface as shown in the figure given below :

When the trolley is released, it is found to move at a speed of 2m s^{-1}.
What potential energy did the spring possess when compressed ? [2]

(*e*) Name the subjective property

(*i*) of sound related to its frequency.

(*ii*) of light related to its wavelength. [2]

Question 2.

(*a*) (*i*) Why is the mechanical advantage of a lever of the second order always greater than one ?

Click for Answer Key: http://www.respaper.com/icse/255/340/3665.pdf

(*ii*) Name the type of single pulley that has a mechanical advantage greater than one. [2]

(*b*) (*i*) What is meant by refraction of light ?

(*ii*) What is the cause of refraction of light ? [2]

(*c*) 'The refractive index of diamond is 2.42'.

What is meant by this statement ? [2]

(*d*) We can burn a piece of paper by focussing the sun rays by using a particular type of lens.

(*i*) Name the type of lens used for the above purpose.

(*ii*) Draw a ray diagram to support your answer. [2]

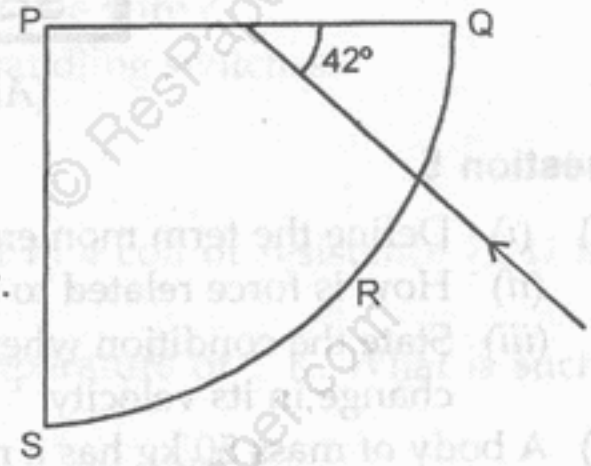

(*e*) A ray of light enters a glass slab PQRS, as shown in the diagram. The critical angle of the glass is 42°. Copy this diagram and complete the path of the ray till it emerges from the glass slab.

Mark the angles in the diagram wherever necessary. [2]

Question 3.

(*a*) State *two* differences between light waves and sound waves. [2]

(*b*) Two waves of the same pitch have their amplitudes in the ratio 2 : 3.

(*i*) What will be the ratio of their loudness ?

(*ii*) What will be the ratio of their frequencies ? [2]

(*c*) Give *two* differences between a d.c. motor and an a.c. generator. [2]

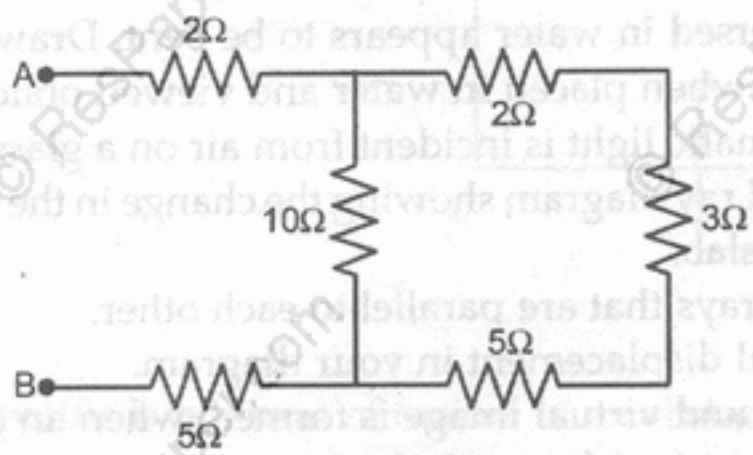

(*d*) Six resistances are connected together as shown in the figure. Calculate the equivalent resistance between the points A and B. [2]

(*e*) (*i*) Which part of an electrical appliance is earthed ?

(*ii*) State a relation between electrical power, resistance and potential difference in an electrical circuit. [2]

Question 4.

(*a*) A device is used to transform 12 V a.c. to 200 V a.c.

(*i*) What is the name of this device ?

(*ii*) Name the principle on which it works. [2]

(*b*) (*i*) Which material is the calorimeter commonly made of ?

(*ii*) Give one reason for using this material. [2]

(*c*) (*i*) Name a metal that is used as an electron emitter.

(*ii*) Give one reason for using this metal. [2]

Click for Answer Key: http://www.respaper.com/icse/255/340/3665.pdf

(*d*) Complete the following nuclear changes :

(*i*) $^{24}_{11}Na \rightarrow ...Mg^{...} + {}^{0}_{-1}\beta$

(*ii*) $^{238}_{92}U \rightarrow ^{234}_{90}Th + ... + Energy.$ [2]

(*e*) (*i*) Which radiation produces maximum biological damage ?

(*ii*) What happens to the atomic number of an element when the radiation named by you in part (*i*) above, are emitted ? [2]

SECTION - II (40 MARKS)

(Attempt any FOUR Questions)

Question 5.

(*a*) (*i*) Define the term momentum.

(*ii*) How is force related to the momentum of a body ?

(*iii*) State the condition when the change in momentum of a body depends only on the change in its velocity. [3]

(*b*) A body of mass 50 kg has a momentum of 3000 kg m s^{-1}. Calculate :

(*i*) the kinetic energy of the body.

(*ii*) the velocity of the body. [3]

(*c*) (*i*) Write a relation expressing the mechanical advantage of a lever.

(*ii*) Write an expression for the mechanical advantage of an inclined plane.

(*iii*) Give *two* reasons as to why the efficiency of a single movable pulley system is always less than 100%. [4]

Question 6.

(*a*) A stick partly immersed in water appears to be bent. Draw a ray diagram to show the bending of the stick when placed in water and viewed obliquely from above. [3]

(*b*) A ray of monochromatic light is incident from air on a glass slab :

(*i*) Draw a labelled ray diagram showing the change in the path of the ray till it emerges from the glass slab.

(*ii*) Name the two rays that are parallel to each other.

(*iii*) Mark the lateral displacement in your diagram. [3]

(*c*) An erect, magnified and virtual image is formed, when an object is placed between the optical centre and principal focus of a lens.

(*i*) Name the lens.

(*ii*) Draw a ray diagram to show the formation of the image with the above stated characteristics. [4]

Question 7.

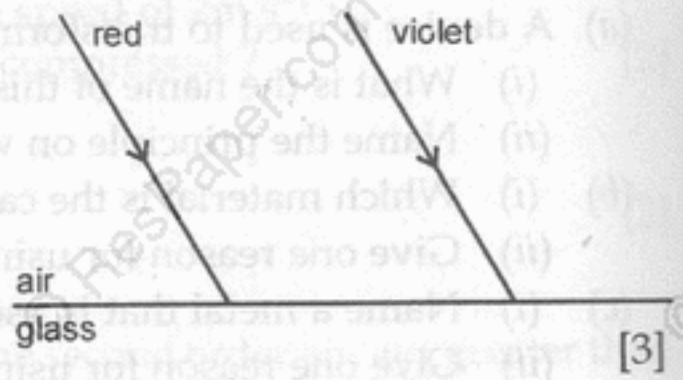

(*a*) Two parallel rays Red and Violet travelling through air, meet the air-glass boundary as shown in the figure :

(i) Will their paths inside the glass be parallel ? Give a reason for your answer.

(ii) Compare the speeds of the two rays inside the glass. [3]

Click for Answer Key: http://www.respaper.com/icse/255/340/3665.pdf

(*b*) (*i*) A man stands at a distance of 68 m from a cliff and fires a gun. After what time interval will he hear the echo, if the speed of sound in air is 340 m s^{-1} ?

(*ii*) If the man had been standing at a distance of 12 m from the cliff would he have heard a clear echo ? [3]

(*c*) (*i*) In what unit does the domestic electric meter measure the electrical energy consumed ? State the value of this unit in S.I. Unit.

(*ii*) Why should switches always be connected to the live wire ?

(*iii*) Give *one* precaution that should be taken while handling switches. [4]

Question 8.

(*a*) Calculate the quantity of heat that will be produced in a coil of resistance 75 Ω if a current of 2 A is passed through it for 2 minutes. [3]

(*b*) (*i*) A substance has nearly zero resistance at a temperature of 1 K. What is such a substance called ?

(*ii*) State any two factors which affect the resistance of a metallic wire. [3]

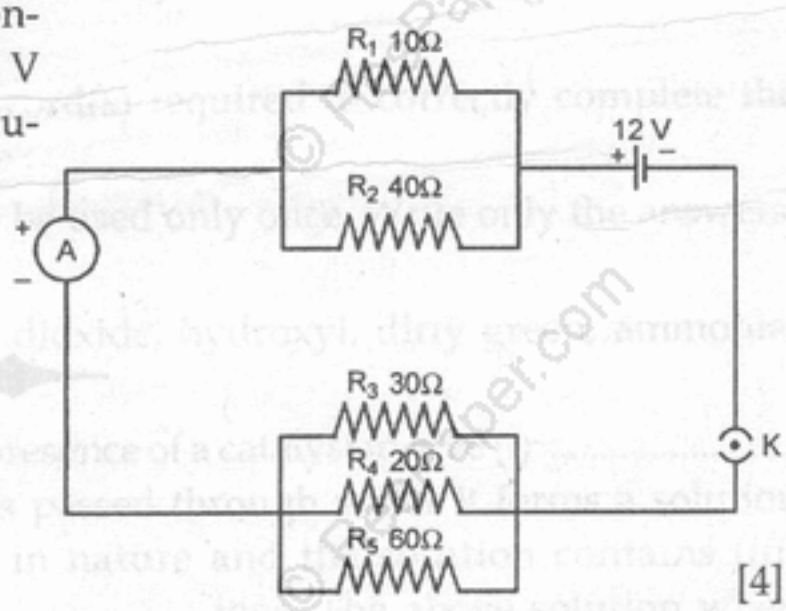

(*c*) Five resistors of different resistances are connected together as shown in the figure. A 12 V battery is connected to the arrangement. Calculate :

(*i*) the total resistance in the circuit.

(*ii*) the total current flowing in the circuit.

[4]

Question 9.

(*a*) (*i*) Define the term 'specific latent heat of fusion' of a substance.

(*ii*) Name the liquid which has the highest specific heat capacity.

(*iii*) Name *two* factors on which the heat absorbed or given out by a body depends. [3]

(*b*) (*i*) An equal quantity of heat is supplied to two substances A and B. The substance A shows a greater rise in temperature. What can you say about the heat capacity of A as compared to that of B ?

(*ii*) What energy change would you expect to take place in the molecules of a substance when it undergoes :

1. a change in its temperature ?
2. a change in its state without any change in its temperature ? [3]

(*c*) 50 g of ice at 0°C is added to 300 g of a liquid at 30°C. What will be the final temperature of the mixture when all the ice has melted ? The specific heat capacity of the liquid is 2.65 J g^{-1} °C^{-1} while that of water is 4.2 J g^{-1} °C^{-1}. Specific latent heat of fusion of ice = 336 J g^{-1}. [4]

Click for Answer Key: http://www.respaper.com/icse/255/340/3665.pdf

Question 10.

(*a*) (*i*) Name the radioactive radiations which have the least penetrating power.

(*ii*) Give *one* use of radio isotopes.

(*iii*) What is meant by background radiation ? [3]

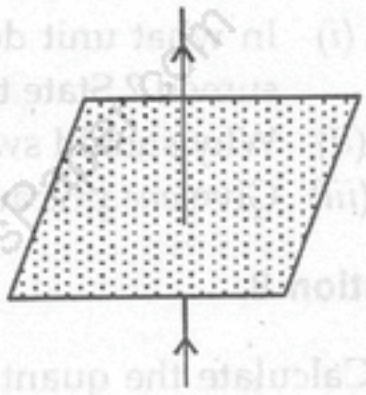

(*b*) (*i*) A straight wire conductor passes vertically through a piece of cardboard sprinkled with iron filings. Copy the diagram and show the setting of iron filings when a current is passed throught the wire in the upward direction and the cardboard is tapped gently. Draw arrows to represent the direction of the magnetic field lines.

(*ii*) Name the law which helped you to find the direction of the magnetic field lines. [3]

(*c*) (*i*) State two ways by which the magnetic field of a solenoid can be made stronger.

(*ii*) What material is used for making the armature of an electric bell ? Give a reason for using this material. [4]

Click for Answer Key: http://www.respaper.com/icse/255/340/3665.pdf