PDF brought to you by ResPaper.com

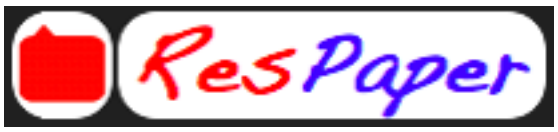

ICSE 2009 : MATHEMATICS

Answer key / correct responses on:

Click link: http://www.respaper.com/icse/410/5019.pdf

Other papers by ICSE : http://www.respaper.com/icse/

Upload and share your papers and class notes on ResPaper.com. It is FREE!
ResPaper.com has a large collection of board papers, competitive exams and entrance tests.

http://www.respaper.com/

MATHEMATICS

(Two hours and a half)

Answers to this Paper must be written on the paper provided separately.

*You will **not** be allowed to write during the first **15** minutes.*

This time is to be spent in reading the question paper.

The time given at the head of this Paper is the time allowed for writing the answers.

*Attempt **all** questions from **Section A** and **any four** questions from **Section B**.*

All working, including rough work, must be clearly shown and must be done on the same sheet as the rest of the answer. Omission of essential working will result in the loss of marks.

The intended marks for questions or parts of questions are given in brackets [ ].

Mathematical tables are provided.

SECTION A (40 Marks)

*Attempt **all** questions from this Section.*

Question 1

(a) Mr. Dubey borrows Rs.1,00,000 from State Bank of India at 11% per annum compound interest. He repays Rs.41,000 at the end of first year and Rs.47,700 at the end of the second year. Find the amount outstanding at the beginning of the third year. [3]

(b) A dice is thrown once. What is the probability that the

(i) number is even

(ii) number is greater than 2? [3]

(c) Find the HCF and LCM of the following polynomials:

$3x^3 - 27x^2 + 60x$ and $x^2 - 16$. [4]

Question 2

(a) Find x and y, if $\begin{bmatrix} 2x & x \\ y & 3y \end{bmatrix}\begin{bmatrix} 3 \\ 2 \end{bmatrix} = \begin{bmatrix} 16 \\ 9 \end{bmatrix}$. [3]

This paper consists of 7 printed pages and 1 blank page.

© Copyright reserved.

Click for Answer Key: http://www.respaper.com/icse/410/5019.pdf

(b) What least number must be added to each of the numbers 5, 11, 19 and 37 so that they are in proportion? [3]

(c) Given that $x + 2$ and $x + 3$ are factors of $2x^3 + ax^2 + 7x - b$. Determine the values of a and b. [4]

Question 3

(a) Solve the inequation and represent the solution set on the number line.

$$-3 + x \le \frac{8x}{3} + 2 \le \frac{14}{3} + 2x, \text{ where } x \in I$$ [3]

(b) Find the value of p for which the lines

$2x + 3y - 7 = 0$ and $4y - px - 12 = 0$ are perpendicular to each other. [3]

(c)

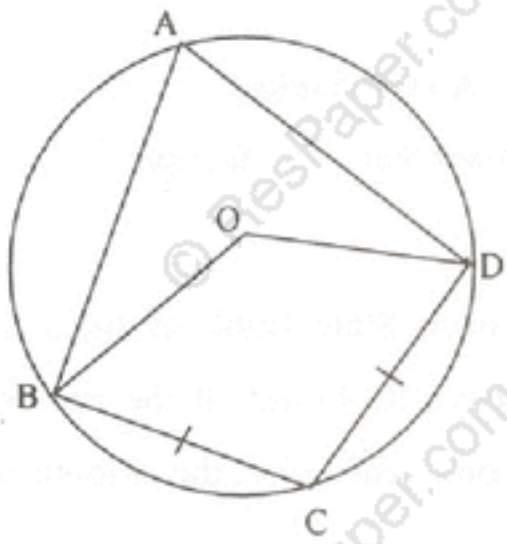

In the given figure O is the centre of the circle, $\angle BAD = 75°$ and chord BC = chord CD. Find (i) $\angle BOC$ (ii) $\angle OBD$ (iii) $\angle BCD$. [4]

Question 4

(a) Find the mean, median and mode of the following distribution:

8, 10, 7, 6, 10, 11, 6, 13, 10 [3]

(b) Without using trigonometric tables evaluate the following:

$$\frac{\sec 17°}{\operatorname{cosec} 73°} + \frac{\tan 68°}{\cot 22°} + \cos^2 44° + \cos^2 46°$$ [3]

Click for Answer Key: http://www.respaper.com/icse/410/5019.pdf

(c)

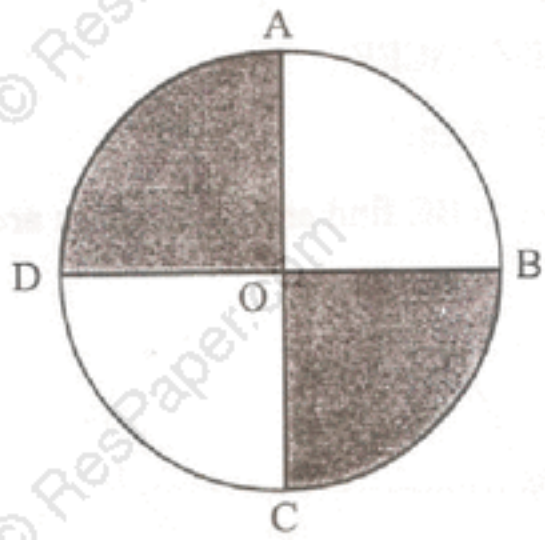

AC and BD are two perpendicular diameters of a circle with centre O.

If AC = 16 cm, calculate the area and perimeter of the shaded part.

(Take $\pi = 3.14$). [4]

SECTION B (40 Marks)

*Attempt any **four** questions from this Section*

Question 5

(a) A shopkeeper bought a TV at a discount of 30% of the listed price of Rs.24,000. The shopkeeper offers a discount of 10% of the listed price to his customer. If the VAT (Value Added Tax) is 10%.

Find: (i) the amount paid by the customer.

(ii) the VAT to be paid by the shopkeeper. [3]

(b) Solve the following quadratic equation and give the answer correct to two significant figures.

$4x^2 - 7x + 2 = 0$. [3]

(c) Use graph paper to answer this question.

(i) Plot the points A(4, 6) and B (1, 2)

(ii) A′ is the image of A when reflected in X-axis.

(iii) B′ is the image of B when B is reflected in the line AA′.

(iv) Give the geometrical name for the figure AB A′B′. [4]

Click for Answer Key: http://www.respaper.com/icse/410/5019.pdf

Question 6

(a)

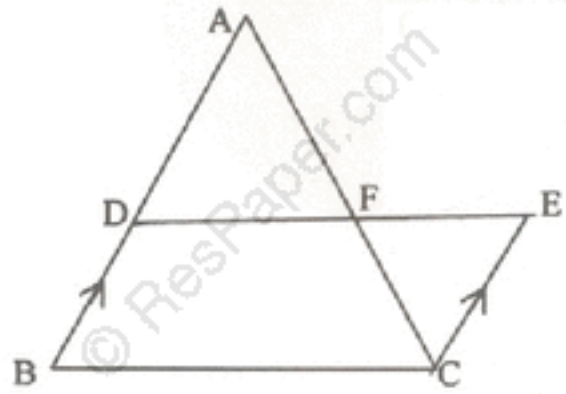

In the given figure, ABC and CEF are two triangles where BA is parallel to CE and AF : AC = 5 : 8.

(i) Prove that $\Delta ADF \sim \Delta CEF$

(ii) Find AD if CE = 6 cm.

(iii) If DF is parallel to BC find area of ΔADF : area of ΔABC. [3]

(b) Prove the following identity:

$$\frac{\sin A}{1+\cos A}+\frac{1+\cos A}{\sin A}=2\operatorname{cosec}A$$ [3]

(c) The following table gives the wages of workers in a factory:

Wages in Rs.	No. of workers
45-50	5
50-55	8
55-60	30
60-65	25
65-70	14
70-75	12
75-80	6

Calculate the mean by the short cut method. [4]

Question 7

(a) Amit Kumar invests Rs.36,000 in buying Rs.100 shares at Rs.20 premium. The dividend is 15% per annum. Find;

(i) The number of shares he buys

(ii) His yearly dividend

(iii) The percentage return on his investment.

Give your answer correct to the nearest whole number. [3]

Click for Answer Key: http://www.respaper.com/icse/410/5019.pdf

(b) What sum of money will amount to Rs.9261 in 3 years at 5% per annum compound interest? [3]

(c) Mr. Mishra has a Savings Bank Account in Allahabad Bank. His pass book entries are as follows:

Date	Particulars	Withdrawals (in Rs.)	Deposits (in Rs.)	Balance (in Rs.)
Jan 4, 2007	By Cash	-	1000.00	1000.00
Jan 11, 2007	By Cheque	-	3000.00	4000.00
Feb 3, 2007	By Cash	-	2500.00	6500.00
Feb 7, 2007	To Cheque	2000.00	-	4500.00
March 3, 2007	By Cash	-	5000.00	9500.00
May 25, 2007	By Cash	-	2000.00	11500.00
June 7, 2007	By Cash	-	3500.00	15000.00
Aug 29, 2007	To Cheque	1000.00	-	14000.00

Rate of interest paid by the bank is 4.5% per annum. Mr. Mishra closes his account on 30th October, 2007. Find the interest he receives. [4]

Question 8

(a) Given that $\frac{a^3+3ab^2}{b^3+3a^2b}=\frac{63}{62}$.

Using Componendo and Dividendo find a : b. [3]

(b)

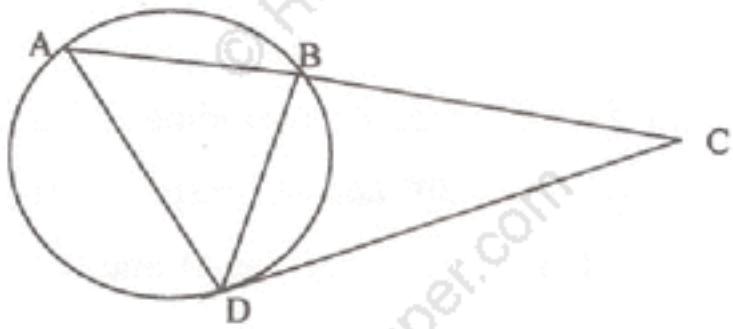

In the above figure AB = 7 cm and BC = 9 cm.

(i) Prove $\Delta ACD \sim \Delta DCB$

(ii) Find the length of CD. [3]

Click for Answer Key: http://www.respaper.com/icse/410/5019.pdf

(c)

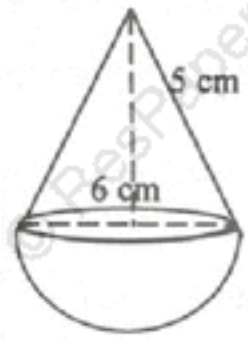

The given figure represents a hemisphere surmounted by a conical block of wood. The diameter of their bases is 6 cm each and the slant height of the cone is 5 cm. Calculate:

(i) the height of the cone.

(ii) the volume of the solid.

[4]

Question 9

(a) Attempt this question on graph paper.

Marks obtained by 200 students in examination are given below:

Marks	0-10	10-20	20-30	30-40	40-50	50-60	60-70	70-80	80-90	90-100
No. of students	5	10	14	21	25	34	36	27	16	12

Draw an Ogive for the given distribution taking 2 cm = 10 marks on one axis and 2 cm = 20 students on the other axis.

From the graph find:

(i) the Median

(ii) the Upper Quartile

(iii) Number of students scoring above 65 marks.

(iv) If 10 students qualify for merit scholarship, find the minimum marks required to qualify. [6]

(b) From two points A and B on the same side of a building, the angles of elevation of the top of the building are 30° and 60° respectively. If the height of the building is 10m, find the distance between A and B correct to two decimal places. [4]

Click for Answer Key: http://www.respaper.com/icse/410/5019.pdf

Question 10

(a) Mrs. Goswami deposits Rs.1000 every month in a recurring deposit account for 3 years at 8% interest per annum. Find the matured value. [3]

(b) Find the equation of a line with x intercept = 5 and passing through the point (4, -7). [3]

(c) In a school the weekly pocket money of 50 students is as follows:

Weekly pocket money in Rs.	40-50	50-60	60-70	70-80	80-90	90-100
No. of students	2	8	12	14	8	6

Draw a histogram and a frequency polygon on the same graph. Find the mode from the graph. [4]

Question 11

(a) The model of a building is constructed with scale factor 1:30.

(i) If the height of the model is 80 cm, find the actual height of the building in metres.

(ii) If the actual volume of a tank at the top of the building is $27m^3$, find the volume of the tank on the top of the model. [2]

(b) The speed of an express train is x km/h and the speed of an ordinary train is 12 km/h less than that of the express train. If the ordinary train takes one hour longer than the express train to cover a distance of 240 km, find the speed of the express train. [4]

(c) Using ruler and compasses construct

(i) a triangle ABC in which AB = 5.5 cm, BC = 3.4 cm and CA = 4.9 cm.

(ii) the locus of points equidistant from A and C.

(iii) a circle touching AB at A and passing through C. [4]

Click for Answer Key: http://www.respaper.com/icse/410/5019.pdf