CLASS : III MATHEMATICS

1. **Swathi wants to know where her dictionary is. Her sister says, "It is on the second shelf from the top of the bookcase. It is also the sixth shelf from the bottom of the bookcase". How many shelves are there on the sister's bookcase?**

   (A) 5 (B) 6

   (C) 7 (D) 8

2. **It is now half past twelve. Which of the following clocks tells the correct time?**

   (A) 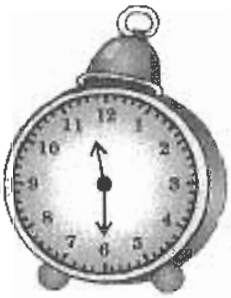

   (B) 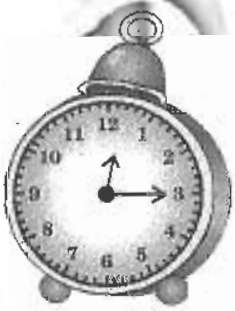

   (C) 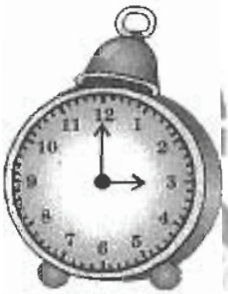

   (D) 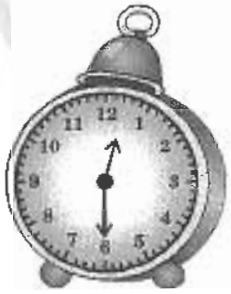

3. **The sum of the largest three digit number and the smallest one digit number is:**

   (A) 1000 (B) 990

   (C) 900 (D) 999

www.examrace.com

4. **Sania has a jug of orange juice.**

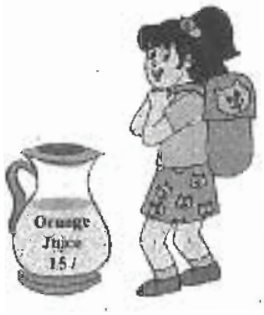

Sania poured all the orange juice into 3 of the 6 containers shown below.

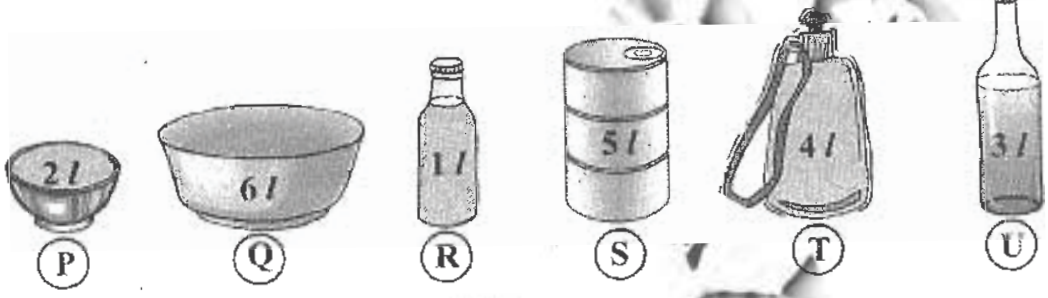

The 3 containers Sania used are:

(A) P, Q, S (B) Q,R, U, S

(C) S, T, U (D) Q, S, T

5.

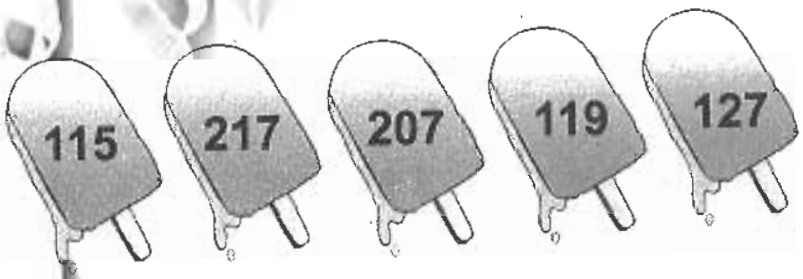

When the numbers are arranged in an order beginning with the smallest.

Number that comes in the middle is:

(A) 119 (B) 207 (C) 115 (D) 127

www.examrace.com

6.

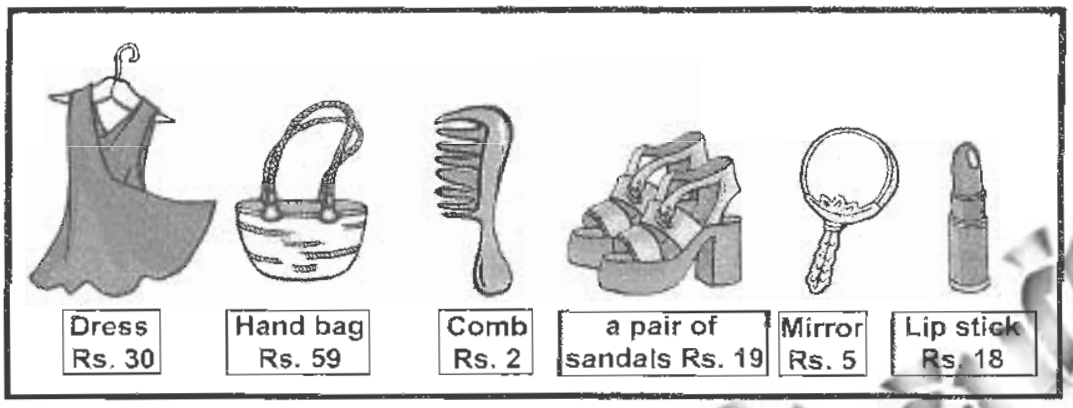

Study the pictures and answer the question.

Manasa goes shopping with Rs. 100.

If Manasa buys a handbag and another item, she will have Rs. 11 left. The other item that she buys is:

(A) lip stick (B) pair of sandals (C) dress (D) comb

7. **Priya goes to the market to buy 10 kg of rice, 4 kg of sugar and 3 kg of tomatoes. She then goes to a grocery shop to buy 6 kg of carrots and 3 kg of potatoes.**

How much more food in kilograms (kg) does she buy at the market than at the grocery store?

(A) 8 kg (B) 6 kg (C) 9 kg (D) 11 kg

8.

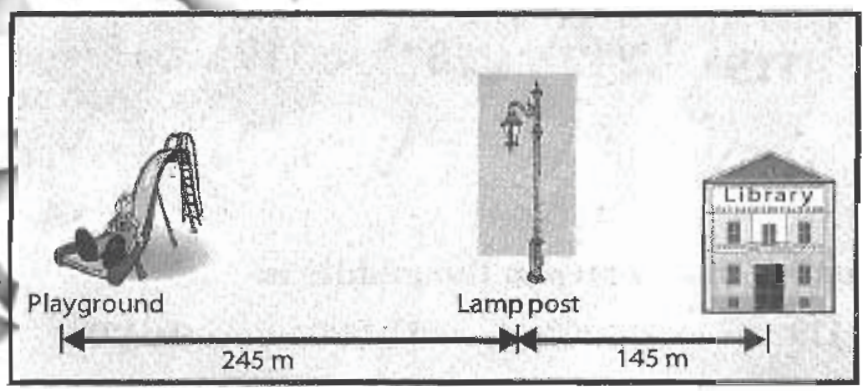

A lamp post is placed between a library and a playground. The lamp post is 145 m away from the library and 245 m away from the playground. How far is the library from the playground?

(A) 3750 cm (B) 450 m (C) 390 m (D) 4500 cm

www.examrace.com

9. Which picture shows a shaded shape that is different from the other three?

(A) 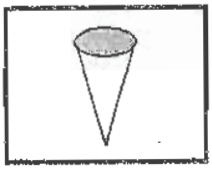

(B) 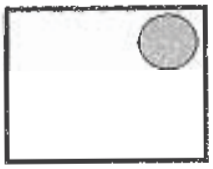

(C) 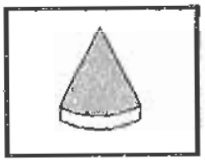

(D) 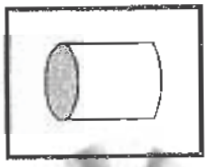

10. Diagram shows a calendar.

MAY 2006

S	M	T	W	T	F	S
	1	2	3	4	5	6
7	8	9	10	11	12	13
14	15	16	17	18	19	20
21	22	23	24	25	26	27
28	29	30	31			

MAY 2009

S	M	T	W	T	F	S
31					1	2
3	4	5	6	7	8	9
10	11	12	13	14	15	16
17	18	19	20	21	22	23
24	25	26	27	28	29	30

17 May 2006 falls on a :

(A) Monday (B) Wednesday

(C) Thursday (D) Friday

11. Numeral for two thousand and sixty-three is:

(A) 2630 (B) 2063

(C) 2603 (D) 263

12. Nisha baked some cookies. She ate 9 of them and her three sons ate 3 cookies each. There were no cookies left. How many cookies did Nisha bake?

(A) 9 (B) 12

(C) 18 (D) 27

www.examrace.com

13.

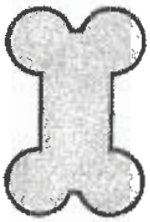

Find the figure which has the same number of straight lines and curved lines as in the figure given below.

(A) 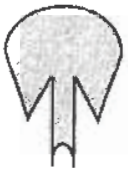 (B) 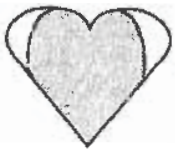 (C) 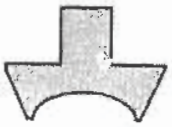 (D) 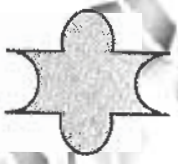

14. Lahari had 3 fifty rupee notes, 2 ten rupee notes and 5 two rupee notes. After she treated her family to dinner, she had Rs. 65 left. How much did the dinner cost?

(A) Rs. 180 (B) Rs. 190

(C) Rs. 245 (D) Rs. 115

15.

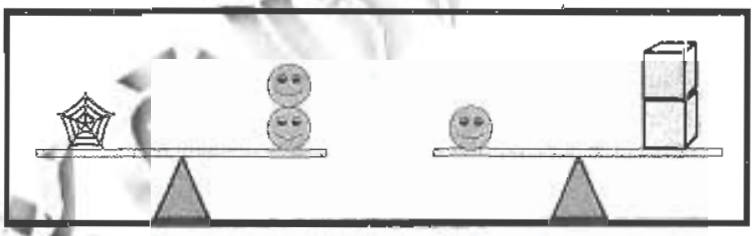

Study the diagram and answer the question that follows.

Which of the following is the heaviest?

(A) 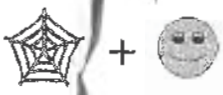

(B) 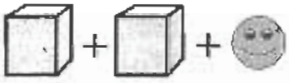

(C) 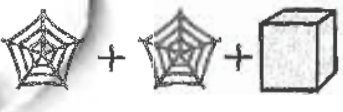

(D) 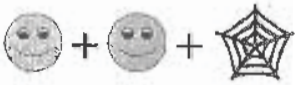

www.examrace.com

16. Find the odd figure in the given alternatives.

(A) 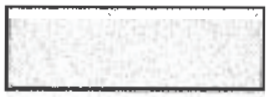

(B) 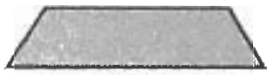

(C) 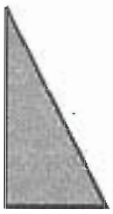

(D) 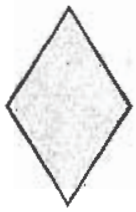

17. Nandini took 1 week to complete a computer project. If she spent 8 hours 35 minutes each day to do the project, how much time did she take altogether to complete the project?

(A) 36 hours 5 minutes (B) 51 hours 5 minutes

(C) 60 hours 5 minutes (D) 97 hours 25 minutes

18. Plastic cups were sold in packets of fives. How many packets would Jerry have to buy, if he needed 377 plastic cups?

(A) 74 (B) 75

(C) 76 (D) 71

19. One litre is equal to:

(A) 2× 250 m*l* (B) 3× 250 m*l*

(C) 500 m*l* (D) 2× 500 m*l*

20. What is the missing number in the box?

$$\begin{array}{r} 3\ 9 \\ +\ \square\ 4 \\ \hline 8\ 3 \\ \hline \end{array}$$

(A) 3 (B) 4 (C) 5 (D) 6

www.examrace.com

21. Which of the following figures have no curved surface?

(A) 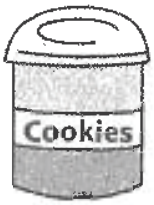

(B) 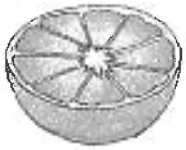

(C) 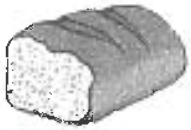

(D) 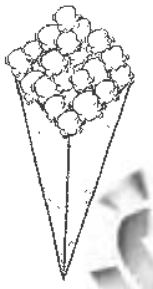

22.

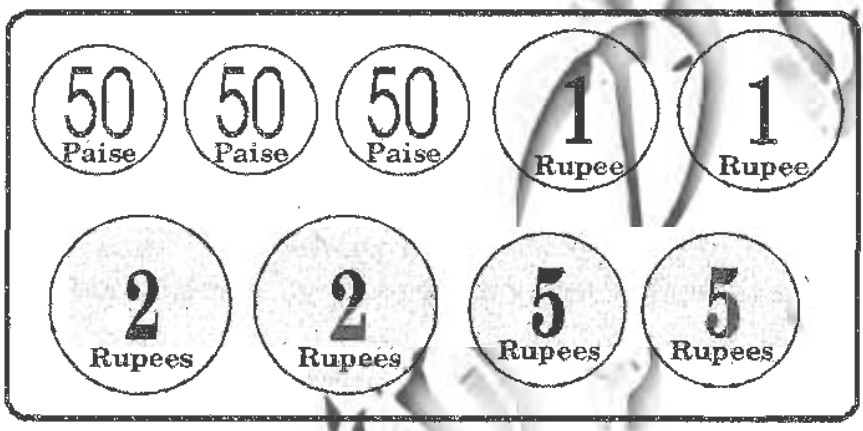

I have the following coins with me.

Which of the following set can I buy with the money that I have?

(A) 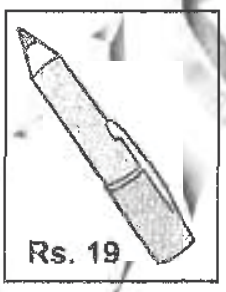

(B) 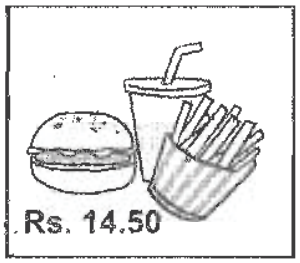

(C) 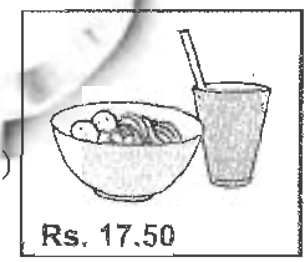

(D) 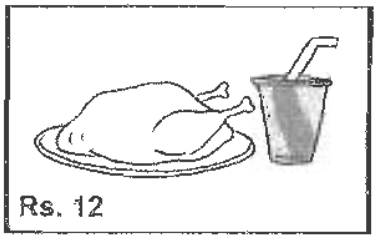

www.examrace.com

23.

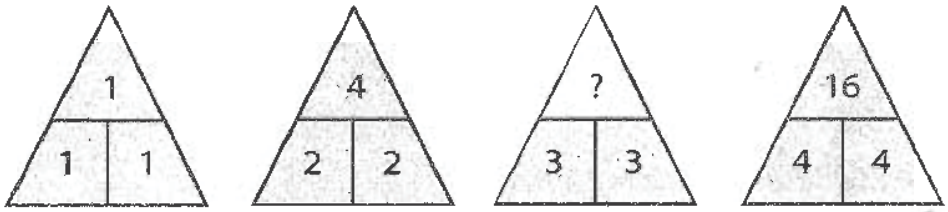

Study the diagram and answer the question that follows.

What is the missing number?

(A) 3 (B) 6 (C) 7 (D) 9

24. Which of the following is the lightest?

(A) 1093 g (B) 1390 g (C) 1 kg 39 g (D) 1 kg 90 g

25.

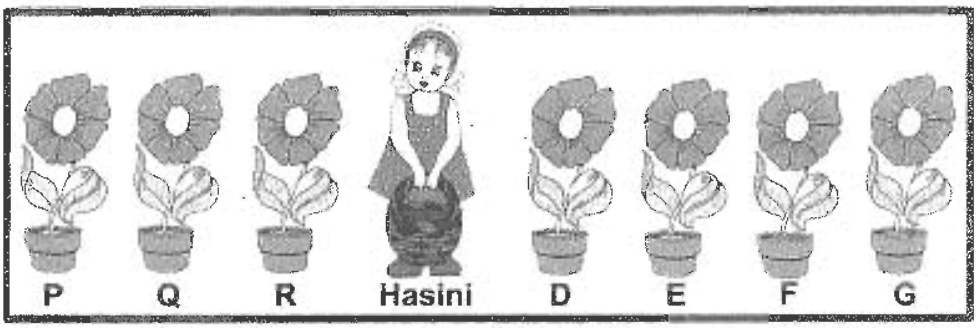

Hasini is standing in line with a row of flower pots.

Flower pot _____ is the 3rd flower pot from Hasini's right.

(A) P (B) R (C) F (D) G

26.

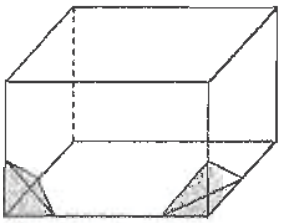

The two shaded corners of the following figure have been cut out.

The two corners that have been cut out have _____ flat surfaces.

(A) rectangular (B) triangular

(C) square (D) rhombus

www.examrace.com

27. Number of days in each of two months which come one after the other but have the same number of days are:

(A) 28 (B) 30 (C) 31 (D) 29

28.

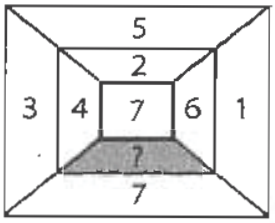

Study the diagram below.

What is the missing number in the diagram?

(A) 8 (B) 4 (C) 3 (D) 0

29. There were some coins in my kiddy bank. I put 28 more coins into it. My brother put another 36 coins into the kiddy bank. There are 98 coins now. How many coins were there at first?

(A) 28 (B) 32 (C) 30 (D) 34

30.

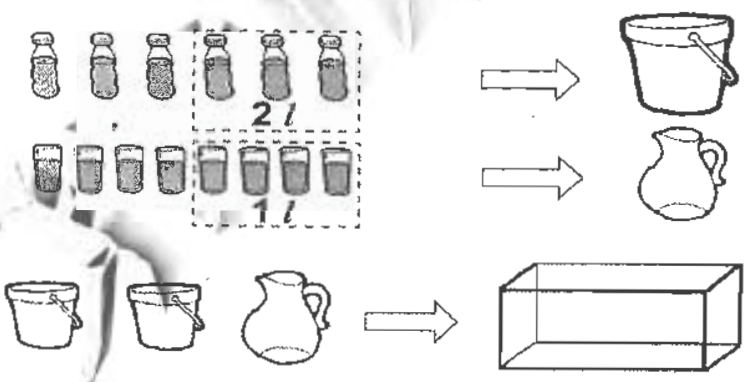

Study the picture below and answer the question.

The tank can hold _____ of water.

(A) 8 *l* (B) 10 *l* (C) 9 *l* (D) 12 *l*

31. Which of the following is the shortest length?

(A) 320 cm (B) 3 m 2 cm

(C) 23 m (D) 2 km 3 m

www.examrace.com

32.

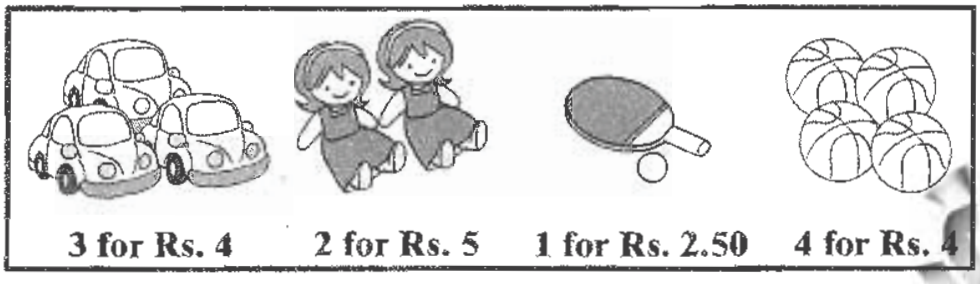

How much does 6 toy cars, 5 dolls and 2 ping pong sets and 2 balls cost?

(A) Rs. 24.50 (B) Rs. 27.50

(C) Rs. 22 (D) Rs. 16

33.

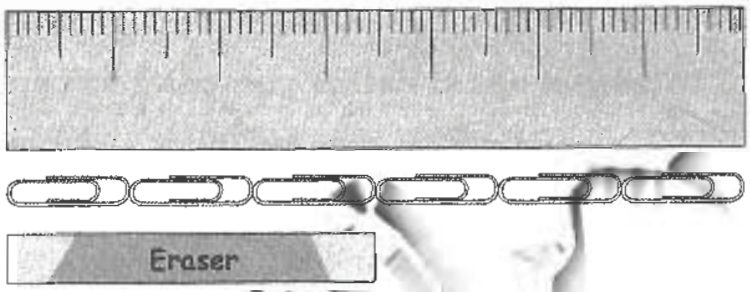

Study the diagram and fill in the blank.

The ruler is _____ (clips) longer than the eraser.

(A) 2 (B) 3 (C) 4 (D) 6

34. When a number is divided by 5, the quotient is 24. What is the product when the same number is multiplied by 2?

(A) 12 (B) 60 (C) 120 (D) 240

35.

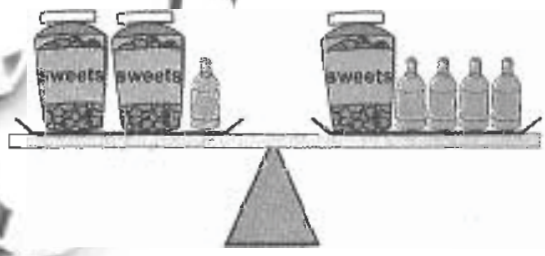

Each stands for 100 g

The mass of the bottle of sweets is :

(A) 200 g (B) 300 g (C) 400 g (D) 500 g

www.examrace.com

36.

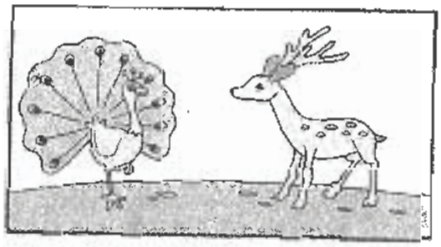

At a zoo, there were peacocks and deer in the same enclosure.

Sunil counted 40 heads and 128 legs altogether.

How many animals of each type were in the enclosure?

(A) 24 deer and 17 peacocks (B) 22 deer and 18 peacocks

(C) 18 deer and 22 peacocks (D) 24 deer and 16 peacocks

37. Find odd one out.

(A) 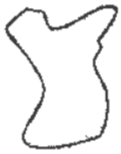 (B) 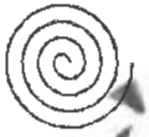 (C) 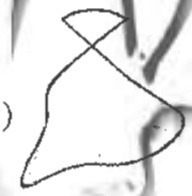 (D) 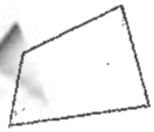

38. How many litres are there in the sum of 3900 m*l* and 3100 m*l*?

(A) 7 *l* (B) 70 *l* (C) 700 *l* (D) 7000 *l*

39. 5 children share 139 blue marbles and 196 red marbles equally. How many marbles did each child get?

(A) 56 (B) 47 (C) 39 (D) 67

40.

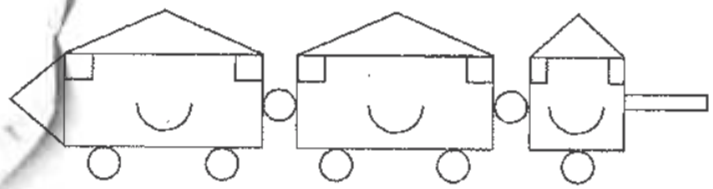

Study the diagram below and answer the question.

There are _____ more squares than rectangles.

(A) 0 (B) 2 (C) 4 (D) 5

www.examrace.com

CLASS : III GENERAL SCIENCE

41. Bears eat fish, berries, nuts and green plants. The bear is:

(A) a producer (B) an omnivore

(C) a herbivore (D) a carnivore

42. Which type of stimuli is NOT detected by our skin?

(A) Heat (B) Light (C) Pain (D) Touch

43. Which of these traffic signs should be put in the place of the word 'No entry'?

(A) 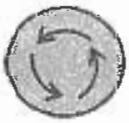 (B) 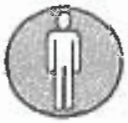 (C) 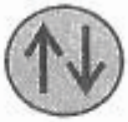 (D) 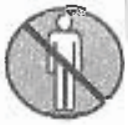

44. Among the following which is the largest?

(A) The Sun (B) The Earth (C) The Moon (D) Venus

45.

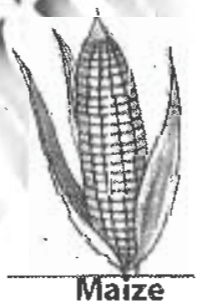

Look at the picture below.

Maize

It is a :

(A) pulse (B) flower (C) spice (D) cereal

46. If there is a weather forecast that says there will be a storm in the next 24 hours, what will you do?

(A) Stay outdoors (B) Stay at home

(C) Wash clothes (D) Play in the rain

www.examrace.com

47.

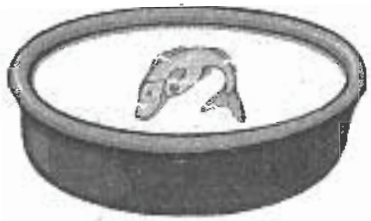

Medha observed a fish and concluded that the fish was no longer alive.

Which of the following observations allow her to draw such a conclusion?

(A) It does not respond to stimuli (B) It has gills and fins

(C) It has body covered with scales (D) It has eyes kept closed

48. Which of the following birds build nest on the ground?

(A) Sparrows (B) Owls (C) Penguins (D) Tailor bird

49. Which of these will be affected in a person who has a disease of the excretory system?

(A) 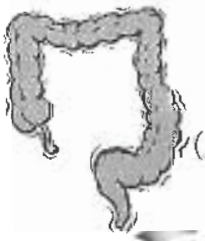 (B) 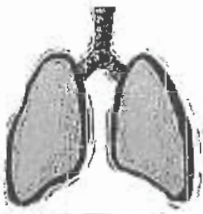 (C) 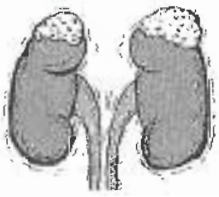 (D) 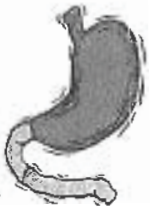

50. Bricks are used to build houses because they are:

(A) hard and strong (B) made of wood

(C) made of plants (D) free from germs

51. What do you call dead plants and animals that have become part of the soil?

(A) Clay (B) Humus (C) Sand (D) Loam

52. Which of the following units is used to measure how hot or cold the water is?

(A) Kilograms (B) Kilometers (C) Degrees celsius (D) Millilitres

53. Snow is a form of water in _____ state.

(A) liquid (B) gaseous (C) solid (D) vapour

www.examrace.com

54. Which of these will you use to closely observe an ant?

(A) 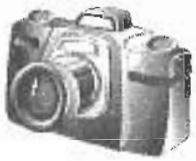 (B) 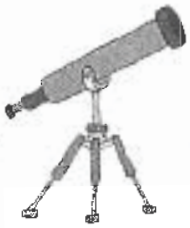 (C) 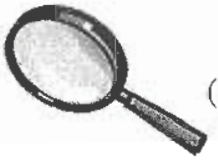 (D) 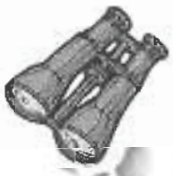

55.

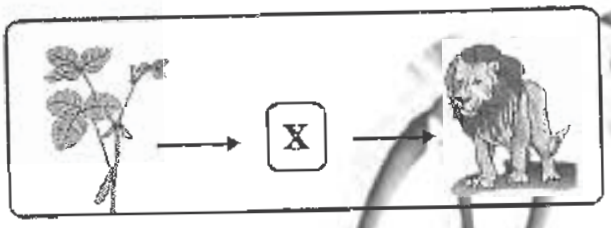

Study the following diagram.

The arrow sign (⟶) means "is eaten by" which of the following animals can 'X' be?

(A) Frog (B) Eagle (C) Fox (D) Deer

56.

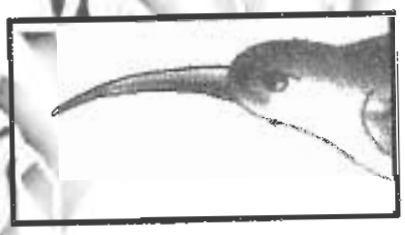

Observe the long, thin and pointed beak of sunbird given below.

The beak is used to:

(A) suck nectar from flowers (B) catch fish

(C) break nuts and grains (D) tear flesh

57.

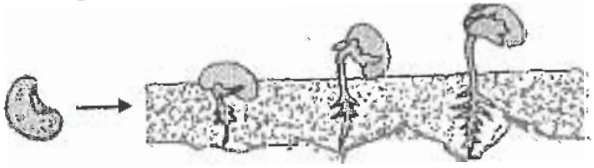

Study the diagram given below.

Which of these is NOT a factor required for the above changes to take place?

(A) Water (B) Air (C) Nutrients (D) Warmth

www.examrace.com

58. Into which of the following layers of soil, the roots of plants do not reach?

(A) Top soil (B) Bedrock

(C) Subsoil (D) All of the above

59. Which system warns a person that milk is too hot to drink?

(A) Circulatory system (B) Nervous system

(C) Muscular system (D) Digestive system

60.

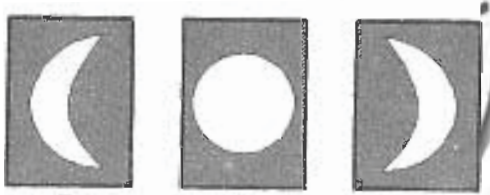

Which of these shows the correct sequence of the phases of the Moon?

(A) Q → R → P (B) P → R → Q

(C) P → Q → R (D) R → Q → P

61.

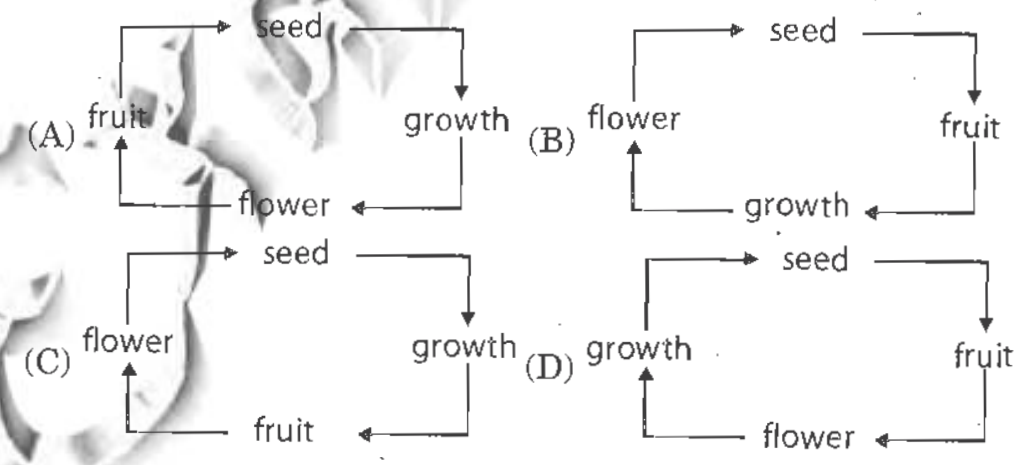

Which of the following drawings best shows the life cycle of mango plants growing naturally in a garden?

www.examrace.com

62.

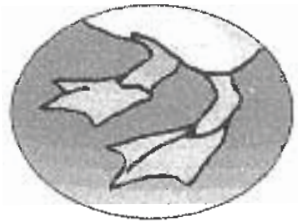

Look at the diagram given below.

Birds witb such feet are most likely to be found in:

(A) deserts (B) lakes (C) forests (D) corn fields

63. We have shorter days and longer nights in:

(A) winter (B) summer (C) rainy (D) spring

64. Which of these supplies the energy that drives the water cycle?

(A) 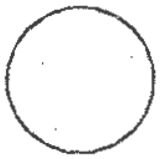 (B) 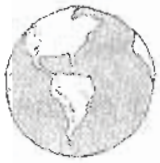 (C) 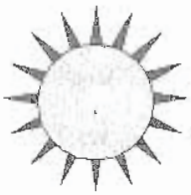 (D) 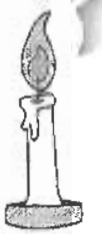

Moon Earth Sun Candle

65. Which of the following fibres are used to weave clothes suitable to wear in month of May?

(A) Cotton (B) Jute (C) Silk (D) Coconut

66. Which one of the following is a difference between glass and paper?

	Glass	Paper
(A)	Living thing	Non-Living thing
(B)	Non-living thing	Living thing
(C)	Non-living thing that was once alive	Non-living thing that was never alive
(D)	Non-living thing that was never alive	Non-living thing that was once alive

67. Smitha wants to send a saree to her friend in Mexico. Which of these forms of communication can she use?

(A) Phone (B) Fax (C) E-mail (D) Post

www.examrace.com

68. The Moon produces no light and yet it shines at night. Which of the following statements give the reason?

(A) The Moon is covered with a thin layer of ice

(B) The Moon has many lamps

(C) The Moon revolves at a very high speed

(D) The Moon reflects the light from the sun

69. Which of the following animals live in water and on land?

(A) 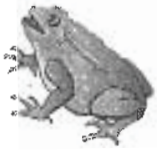 (B) 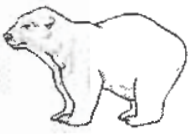 (C) 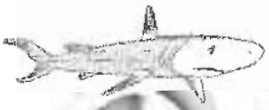 (D) 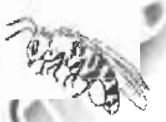

70. Which of the following is the best way of keeping our surroundings clean?

(A) Throwing garbage on the road

(B) Letting waste water to flow on the road

(C) Throwing garbage into covered bins

(D) Spitting in the open

71.

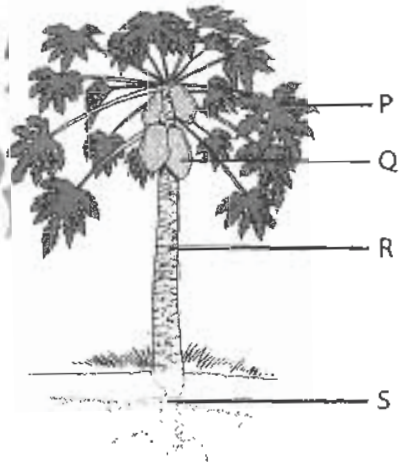

Which part of the papaya tree makes food?

(A) P (B) Q (C) R (D) S

www.examrace.com

72. All of the characteristics listed above belong to:

Characteristics of a bird
1. Short and hooked beak
2. Two toes front and two back
3. Cling to trees

(A) 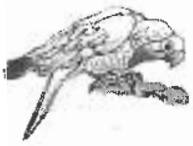 (B) 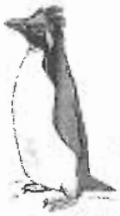 (C) 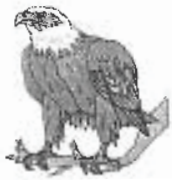 (D) 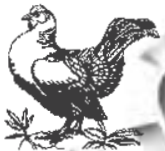

Parrot Penguin Eagle Hen

73.

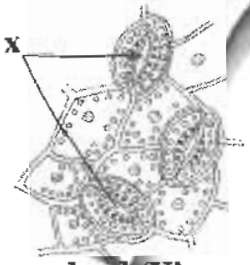

The diagram below shows tiny openings on the underside of a leaf.

The tiny openings marked 'X' are called:

(A) stomata (B) feelers (C) buds (D) cotyledons

74.

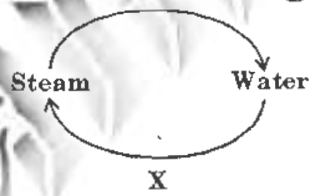

The diagram below shows the changes in the state of water.

Name the process 'X'

(A) Boiling (B) Freezing (C) Melting (D) Condensation

75.

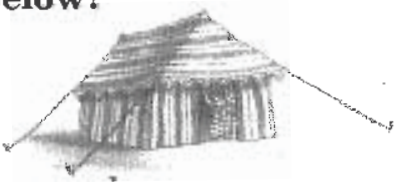

Which of the following statements is true about the house given below?

(A) It is a temporary house
(B) It is made up of canvas
(C) It can be easily moved from one place to another place
(D) All of the above

www.examrace.com

KEY FOR THE Q.P.-2010

1. C	2. D	3. A	4. D	5. D	6. C	7. A	8. C
9. C	10. B	11. B	12. C	13. D	14. D	15. C	16. C
17. C	18. C	19. D	20. B	21. D	22. C	23. D	24. C
25. A	26. B	27. C	28. D	29. D	30. B	31. B	32. B
33. B	34. D	35. B	36. D	37. B	38. A	39. D	40. A
41. B	42. B	43. D	44 A	45. D	46. B	47. A	48. C
49. C	50. A	51. B	52. C	53. C	54. C	55. D	56. A
57. C	58. B	59. B	60. D	61. A	62. B	63. A	64. C
65. A	66. D	67. D	68. D	69. A	70. C	71. A	72. A
73. A	74. A	75. D					

www.examrace.com