Code: DE15 **Subject: CONTROL ENGINEERING**
Time: 3 Hours **DECEMBER 2010** **Max. Marks: 100**

NOTE: There are 9 Questions in all.

- **Question 1 is compulsory and carries 20 marks. Answer to Q.1 must be written in the space provided for it in the answer book supplied and nowhere else.**
- **The answer sheet for the Q.1 will be collected by the invigilator after half an hour of the commencement of the examination.**
- **Out of the remaining EIGHT Questions answer any FIVE Questions. Each question carries 16 marks.**
- **Any required data not explicitly given, may be suitably assumed and stated.**

Q.1 Choose the correct or best alternative in the following: (2 × 10)

a. The dead time model $e^{-s\tau_D}$ may be approximated by the transfer function

(A) $\dfrac{1-\frac{\tau_D}{2}s}{1+\frac{\tau_D}{2}s}$ **(B)** $\dfrac{1+\frac{\tau_D}{2}s}{1-\frac{\tau_D}{2}s}$

(C) $\dfrac{1-\tau_D s}{1+\tau_D s}$ **(D)** $\dfrac{1+\tau_D s}{1-\tau_D s}$

b.

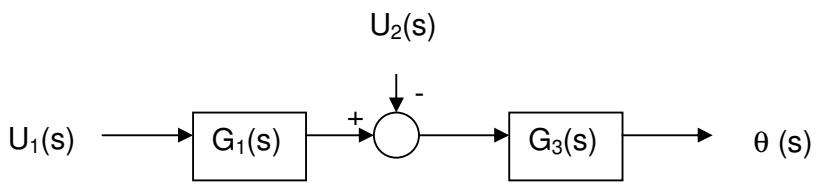

In the block diagram shown below, the output $\theta(s)$ is equal to

(A) $U_1(s)+U_2(s)$ **(B)** $U_1(s)G_1(s)+U_2(s)G_3(s)$
(C) $U_1(s)G_1(s)G_3(s)-U_2(s)G_3(s)$ **(D)** $U_1(s)G_1(s)-U_2(s)G_3(s)$

c. If the system has multiple poles on jω axis, the system is

(A) Stable **(B)** Unstable
(C) Marginaly stable **(D)** Conditionally stable

d. The describing equation of the mass-damper-spring system is given by

$$2\frac{d^2x}{dt^2}+\frac{dx}{dt}+0.5x=f(t)\ ,$$

Where *f(t)* is external force acting on the system and *x* is the displacement of the mass. The steady state displacement to a force 2 Newton is given by

(A) 4m **(B)** 0.5m
(C) 2m **(D)** 0.25m

e. A unity feedback system has open-loop transfer function G(s). The steady-state error is zero for

(A) step input and type-1 G(s)
(B) ramp input and type-1 G(s)
(C) step input and type-0 G(s)
(D) ramp input and type-0 G(s)

f. Integral error compensation in a control system

(A) Minimizes steady state error **(B)** Increases steady state error
(C) Improves transient response **(D)** none of these

g. For converting the angular position of a shaft which of the following transducer can be used

(A) LVDT **(B)** Synchro
(C) Thermocouple **(D)** AC servomotor

h. A unity feedback system has an open loop transfer function $G(s) = \frac{K}{s(s^2 + 4s + 13)}$. The centroid of the asymptotes of the root locus plot lies at

(A) -4 **(B)** -4/3
(C) 4 **(D)** -13

i. The undamped natural frequency ω_n and resonant frequency ω_r of a second order system with damping ratio less than 0.7, are related

(A) $\omega_n = \omega_r$ **(B)** $\omega_n > \omega_r$
(C) $\omega_n < \omega_r$ **(D)** none of these

j. With feedback _____ increases.

(A) system stability **(B)** system gain
(C) system accuracy **(D)** All of the above

Answer any FIVE Questions out of EIGHT Questions.
Each question carries 16 marks.

Q. 2 a. The transfer function of a first order process is given by

$$\frac{Y(s)}{R(s)} = G(s) = \frac{K}{\tau s + 1}$$ where τ is the time constant of the system

(a) Find the impulse response to an impulse of strength A.
(b) Find the step response to a step of strength A
(c) Find the ramp response to ramp function of slope A.

Identify the steady state and transient components of response in each case. **(12)**

b. Draw the basic structure of the feedback control system. Name the parts of it and explain the function of each part briefly. **(4)**

Q. 3

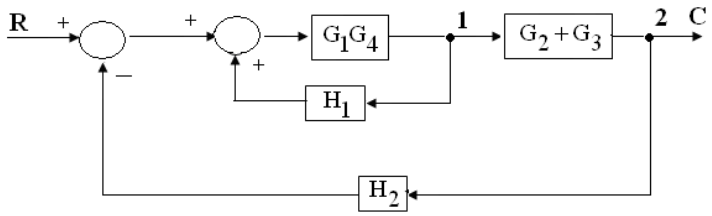

Fig.1

a. Reduce the block diagram shown in Fig.1 below and obtain the transfer function. **(10)**

b. Explain with neat sketches the construction and working of ac servo motor. **(6)**

Q. 4

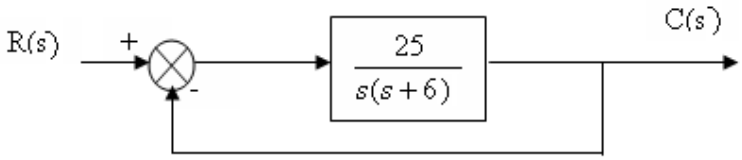

Fig.2

For the unity feedback system shown below, obtain (i) the closed loop transfer function, (ii) damping ratio,(iii) natural frequency, (iv) rise time , (v) peak time (vi) settling time and (vii) steady state error and (viii) % peak overshoot, if subjected to unit step input. **(16)**

Q. 5 a. A unity feedback control system has an open loop pole transfer function given as $G(s) = \frac{K(s^2+5s+6)}{s(s+1)}; K \geq 0$ .Make rough sketch of root locus plot, explicitly identifying the centroid, the asymptotes, and the breakaway points. **(10)**

b. Discuss the effect of system- type 0, type I and type II for unit step input on steady state error constants. **(6)**

Q. 6 Draw the Bode plot for the following transfer function $GH(s) = \frac{80}{s(s+2)(s+20)}$ Determine the stability margins. **(16)**

Q.7 a. Using Nyquist Criterion determine the stability of the close loop system having the open loop transfer function $GH(s) = \frac{s+2}{s^2}$. **(8)**

b. What is Nichols chart? How can we identify resonance peak and bandwidth from Nichols chart? **(8)**

Q. 8 a. The transfer function of a lag-lead compensator is given by

$$D(s) = \left(\frac{\tau_1 s + 1}{\beta\tau_1 s + 1}\right)\left(\frac{\tau_2 s + 1}{\alpha\tau_2 s + 1}\right) \qquad \beta > 1,\ \alpha < 1, \tau_1, \tau_2 > 0$$

Give an op-amp circuit that realizes this D(s). **(8)**

b. Explain the tuning of PID controller used for controlling industrial processes. **(8)**

Q. 9

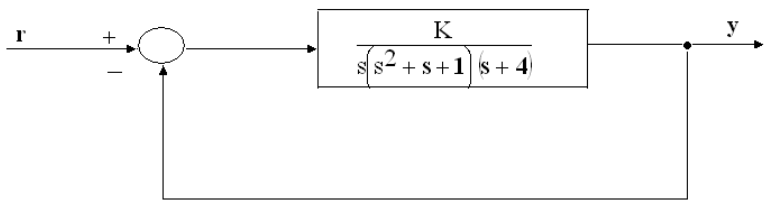

Fig. 3

a. Consider the closed –loop system shown in Fig.3. Determine the range of K for which the system is stable. **(8)**

b. Write notes on: **(8)**
(i) Modes of feedback control
(ii) Lead and Lag Compensation